Name Date

8 TIMES TABLE - BEARS SHEET 2

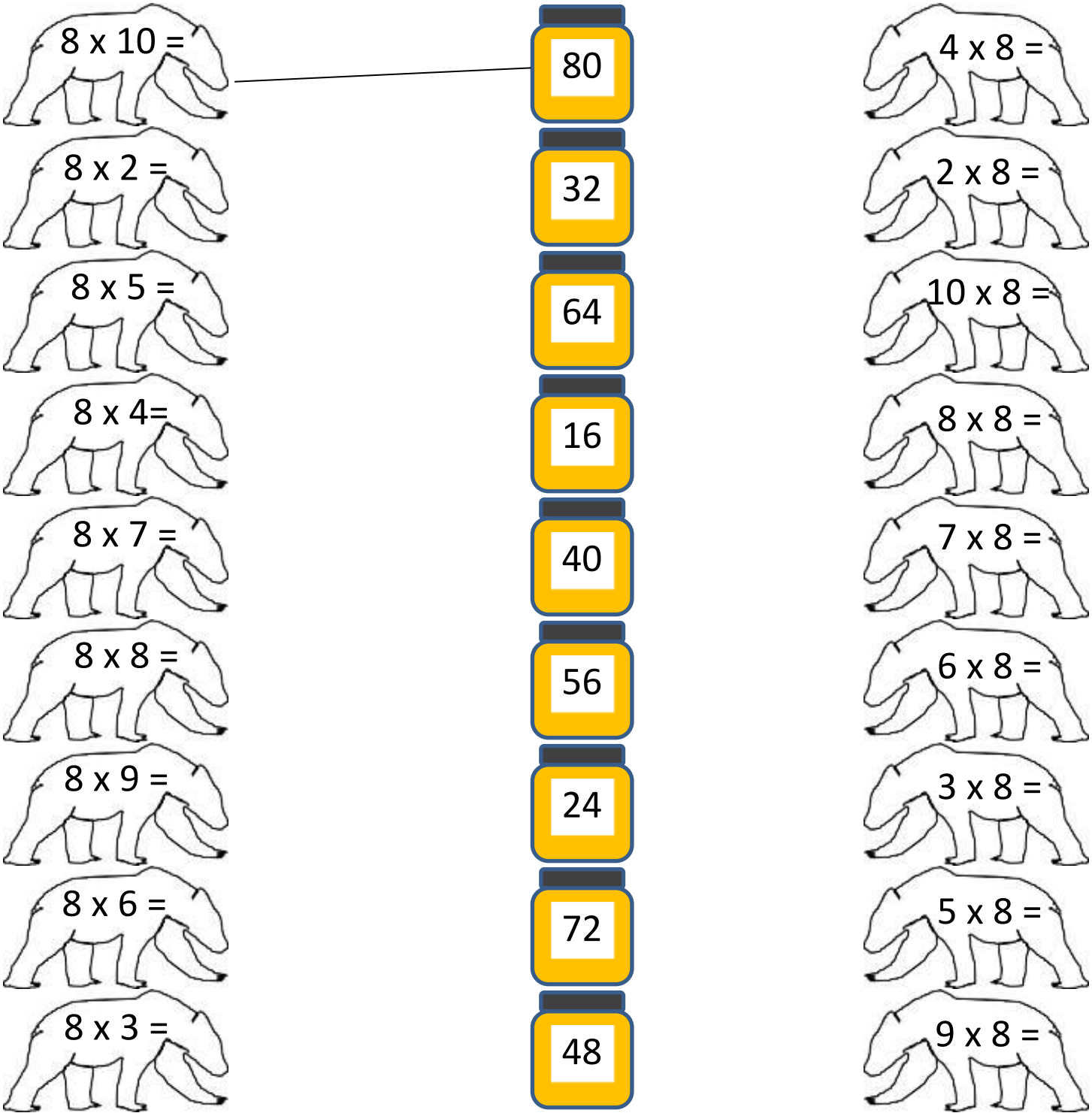

Draw a line to match each bear to his pot of honey.

Name Date

8 TIMES TABLE - BEARS SHEET 2 ANSWERS

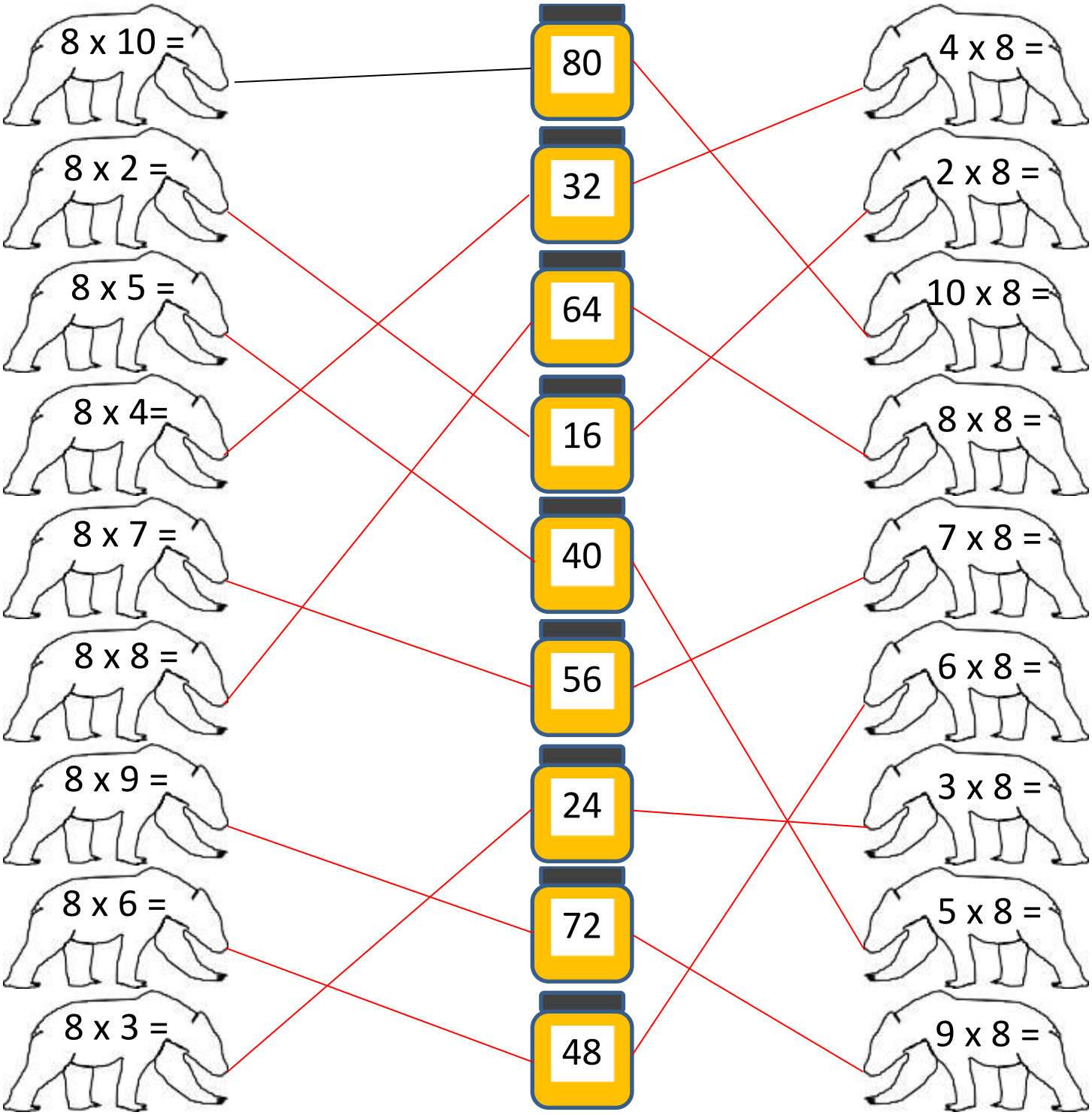