Name Date

12 TIMES TABLE - BEARS SHEET 1

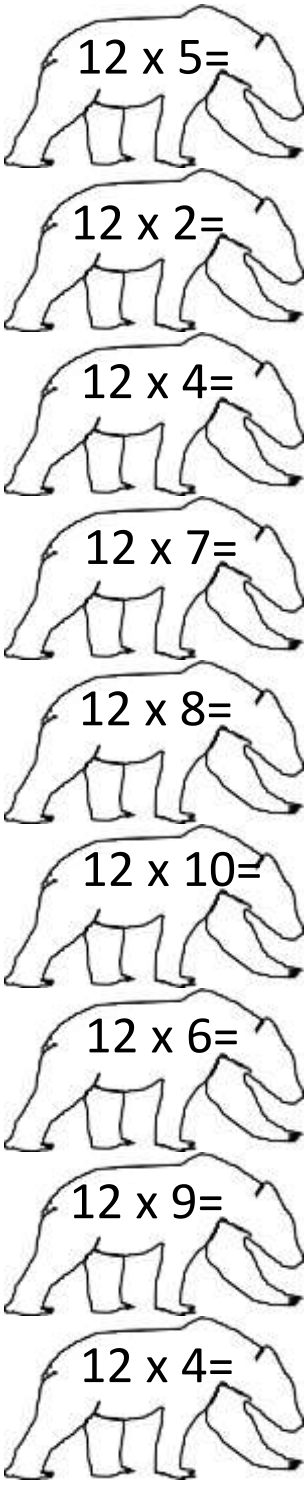

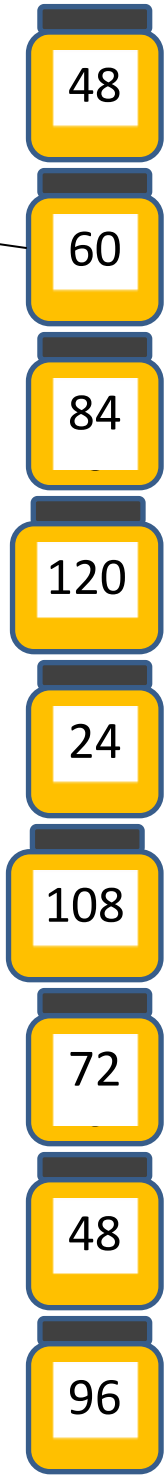

Draw a line to match each bear to his pot of honey.

Name Date

12 TIMES TABLE - BEARS SHEET 1 ANSWERS

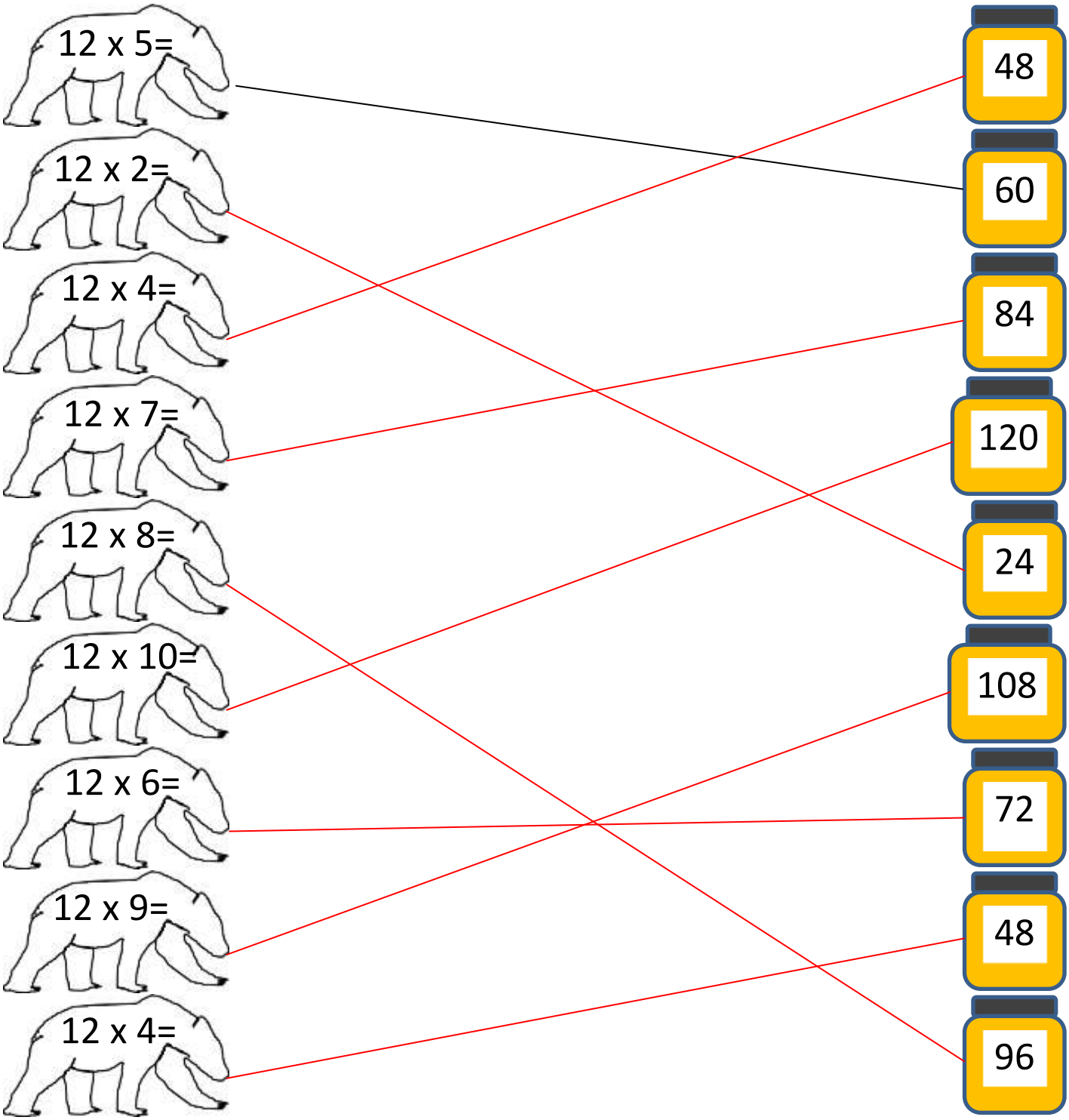