Name Date

10 TIMES TABLE - COUNT BY 10s MAZE

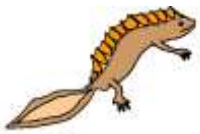

Help Newton to find his way out of the maze by shading the path counting in 10s up to 100.

IN →	10	21	19	62	38	
	20	30	31	90	100	OUT →
	29	40	24	80	103	
	46	50	60	70	95	
	61	55	72	67	44	

Count by 10s up to 100

10 → ___ → ___ → ___ → ___ → ___ → ___ → ___ → ___ → ___

Match the multiplication fact to the correct repeated addition facts.

10 x 3	10 + 10 + 10 + 10 + 10 + 10 + 10
10 x 2	10 + 10 + 10
10 x 5	10 + 10 + 10 + 10 + 10
10 x 4	10 + 10 + 10 + 10 + 10 + 10
10 x 7	10 + 10 + 10 + 10
10 x 6	10 + 10

Name Date

10 TIMES TABLE - COUNT BY 10s MAZE ANSWERS

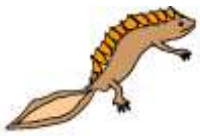

Help Newton to find his way out of the maze by shading the path counting in 10s up to 100.

IN →

10	21	19	62	38
20	30	31	90	100
29	40	24	80	103
46	50	60	70	95
61	55	72	67	44

→ OUT

Count by 10s up to 100

10 → 20 → 30 → 40 → 50 → 60 → 70 → 80 → 90 → 100

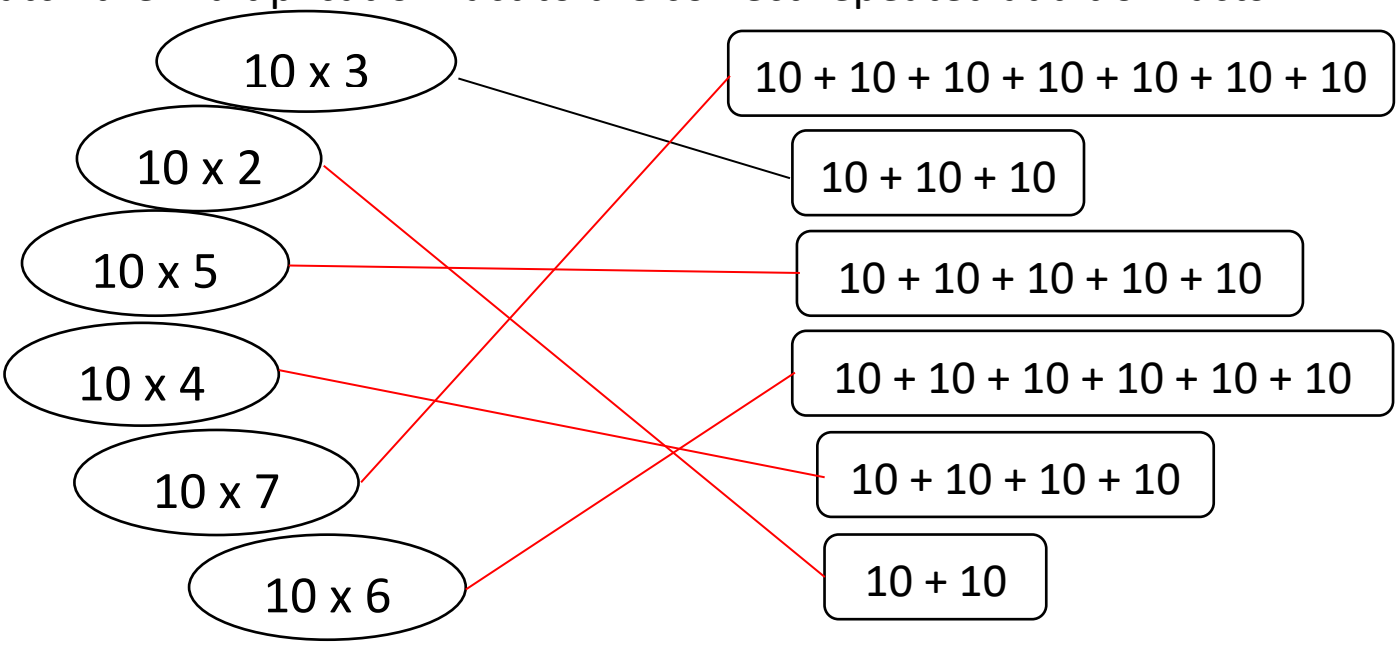

Match the multiplication fact to the correct repeated addition facts.