Name Date

10 TIMES TABLE - BEARS

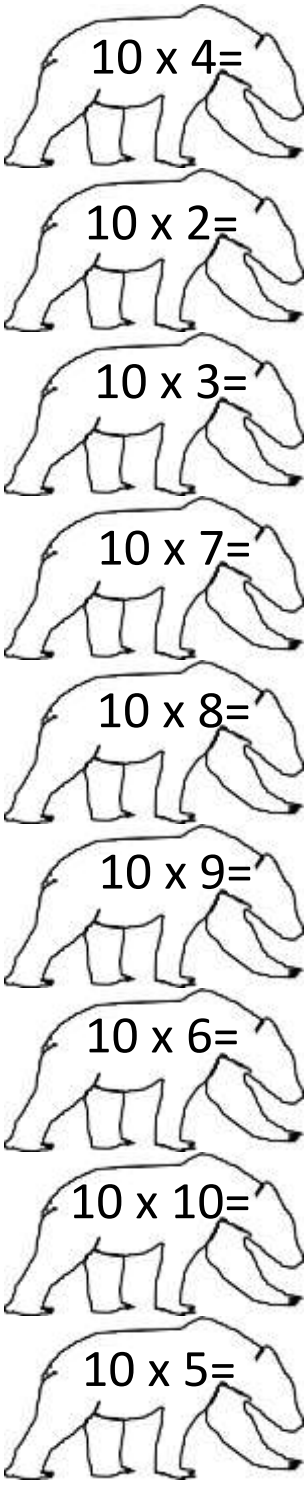

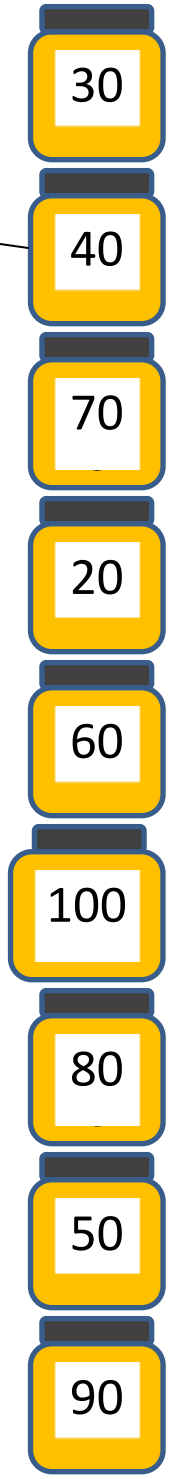

Draw a line to match each bear to his pot of honey.

Name Date

10 TIMES TABLE - BEARS ANSWERS

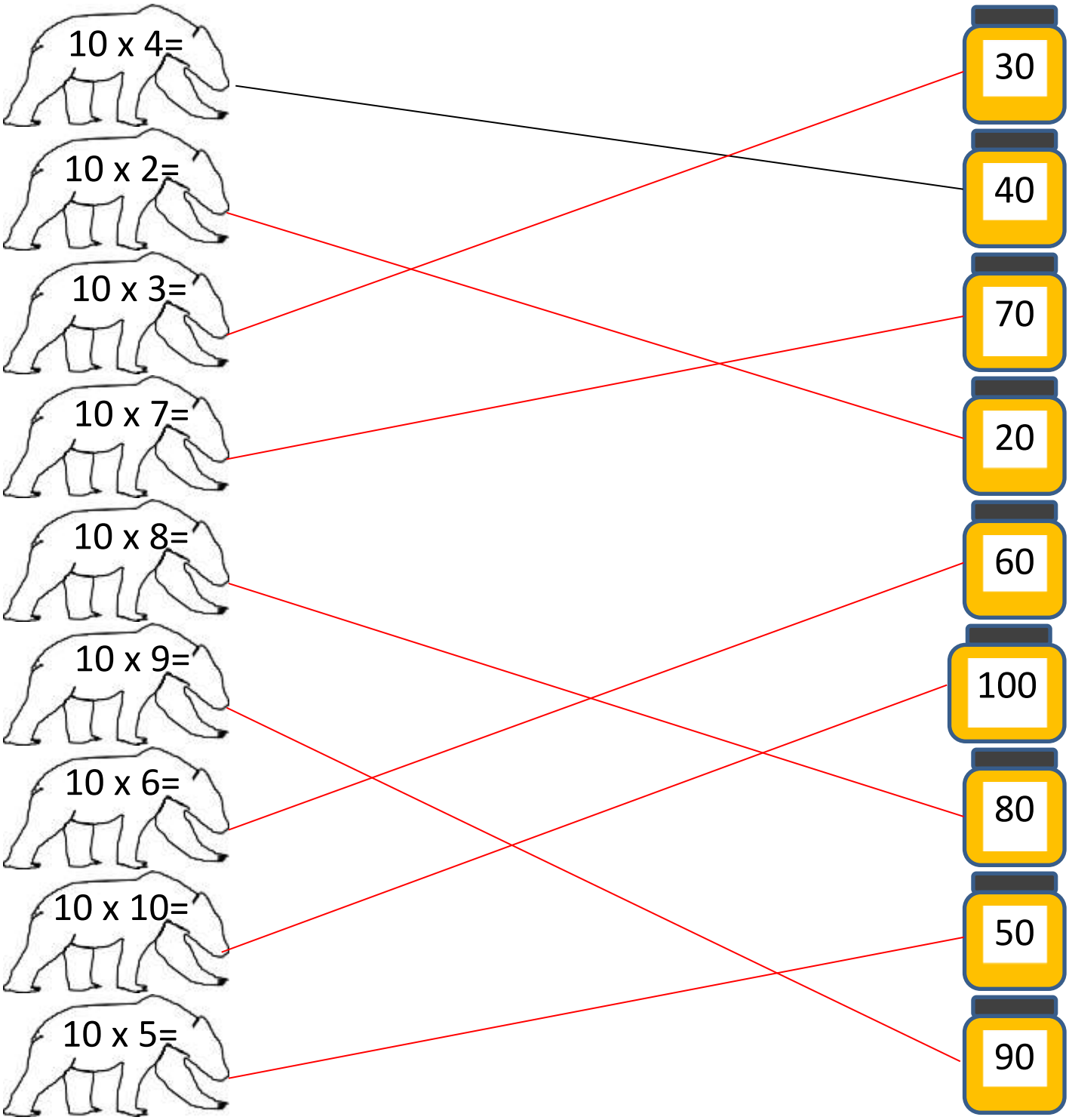