Name Date

TELLING THE TIME - QUARTER TO SHEET 3

Match the times. The first one is done for you.

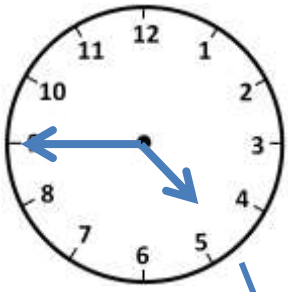	Quarter to 6	5:45
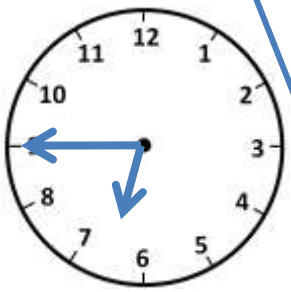	Quarter to 1	4:45
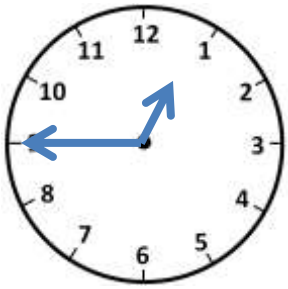	Quarter to 5	10:45
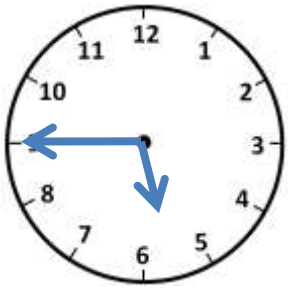	Quarter to 11	6:45
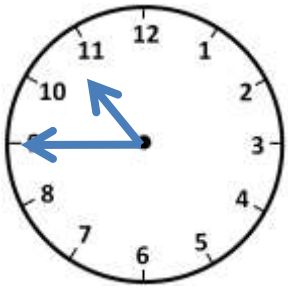	Quarter to 7	12:45

Name Date

TELLING THE TIME - QUARTER TO SHEET 3 ANSWERS

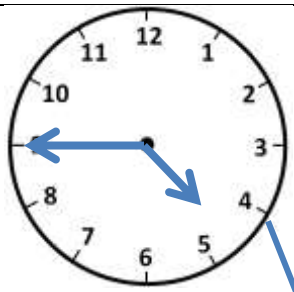	Quarter to 6	5:45
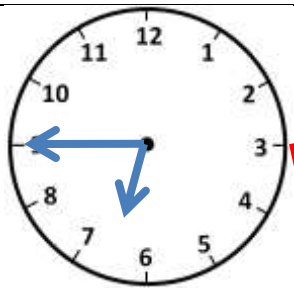	Quarter to 1	4:45
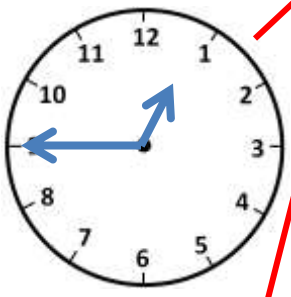	Quarter to 5	10:45
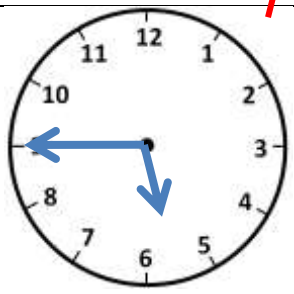	Quarter to 11	6:45
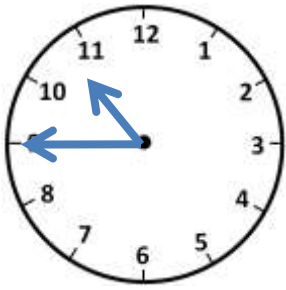	Quarter to 7	12:45