Name Date

TELLING THE TIME - QUARTER PAST SHEET 3

Match the times. The first one is done for you.

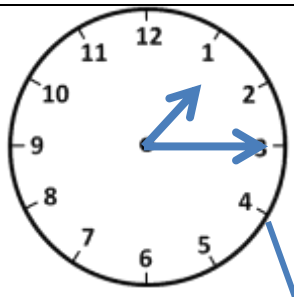	Quarter past 11	5:15
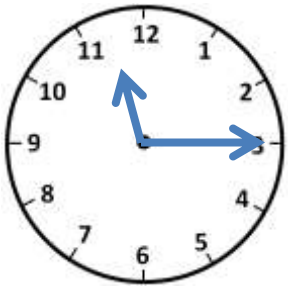	Quarter past 8	1:15
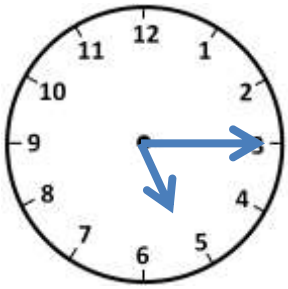	Quarter past 1	11:15
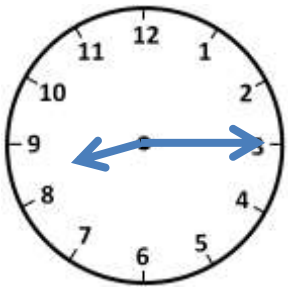	Quarter past 12	8:15
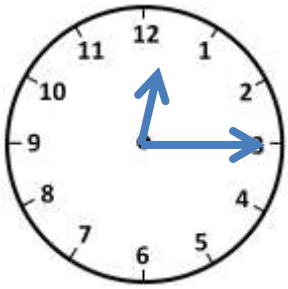	Quarter past 5	12:15

Name Date

TELLING THE TIME - QUARTER PAST

SHEET 3 ANSWERS

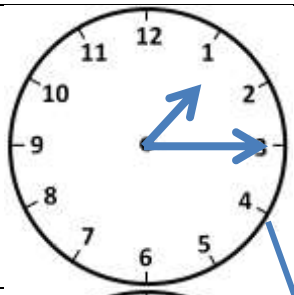	Quarter past 11	5:15
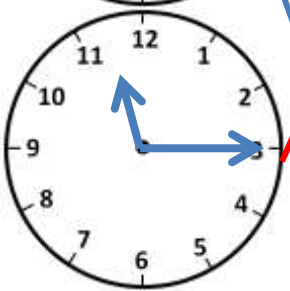	Quarter past 8	1:15
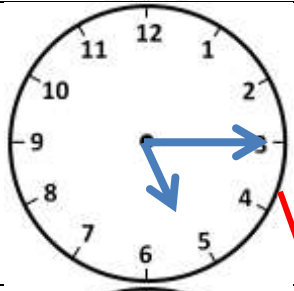	Quarter past 1	11:15
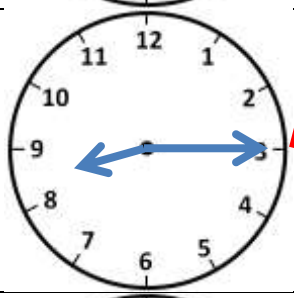	Quarter past 12	8:15
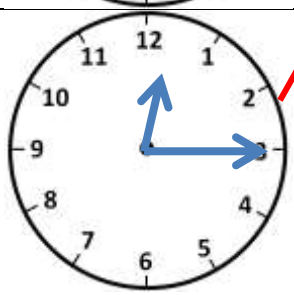	Quarter past 5	12:15