Name Date

RECTANGLE UP PUZZLE

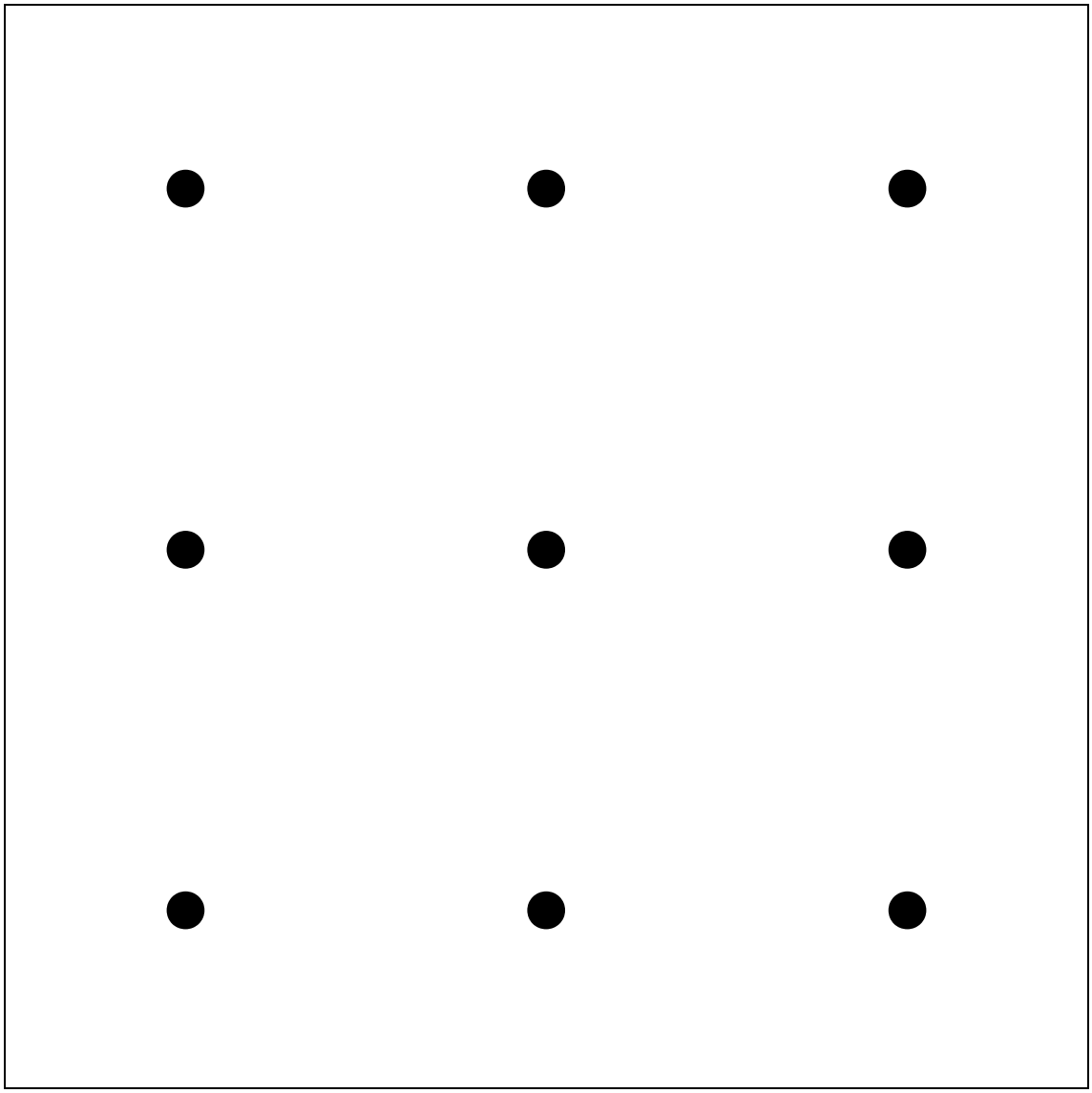

Draw as many rectangles as you can using the dots on the grid below.

How many possible rectangles can you draw on the grid? _____

Hint: remember - a square is also a type of rectangle.

Name Date

RECTANGLE UP PUZZLE GRIDS

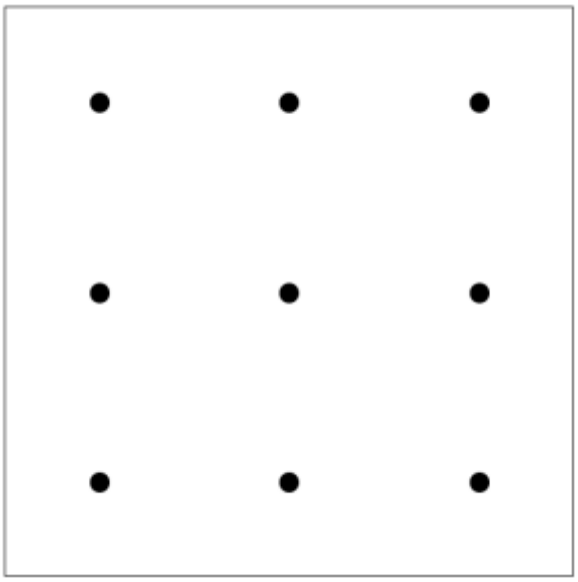

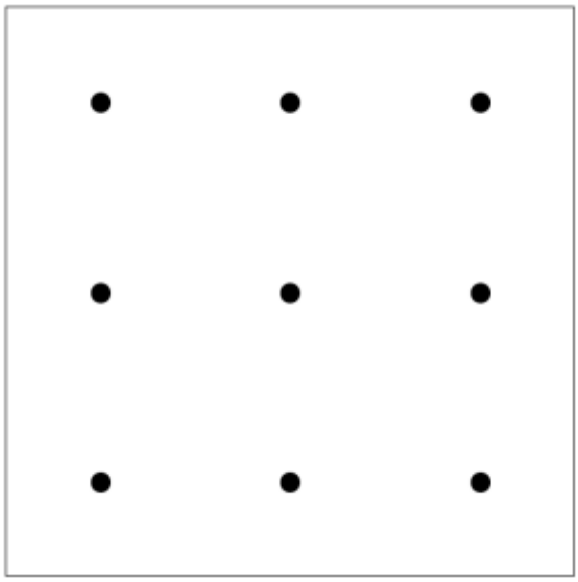

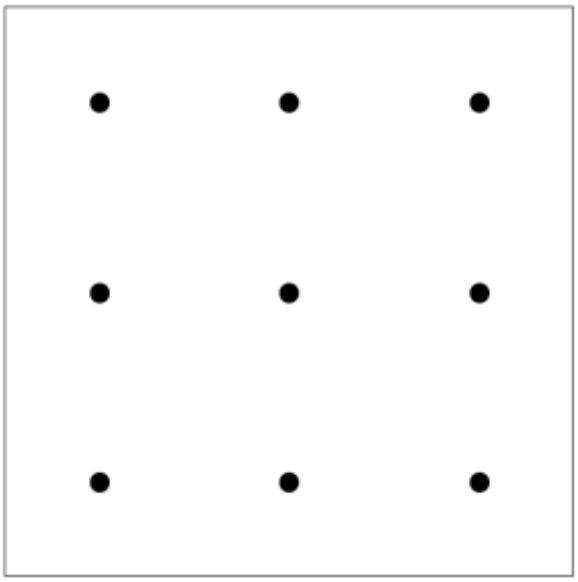

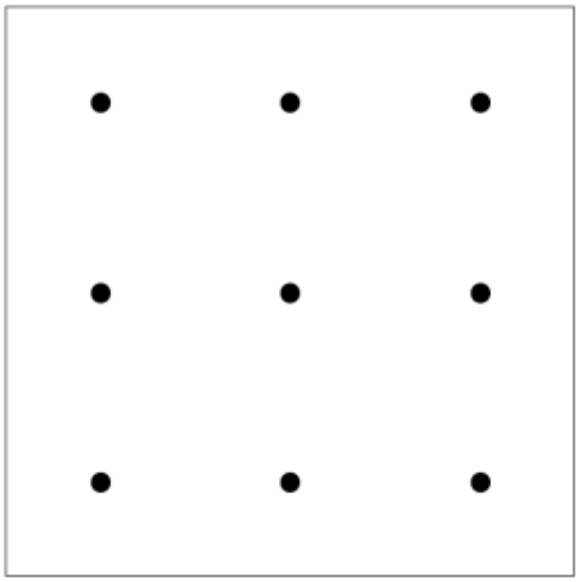

Use these grid to help you draw different rectangles.

Name Date

RECTANGLE UP PUZZLE ANSWERS

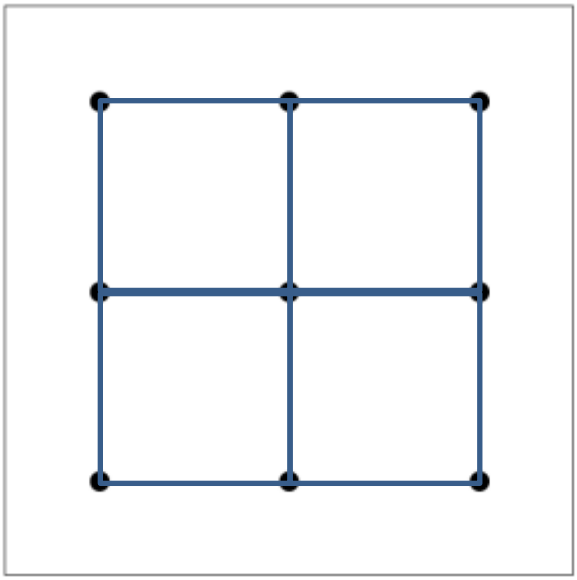

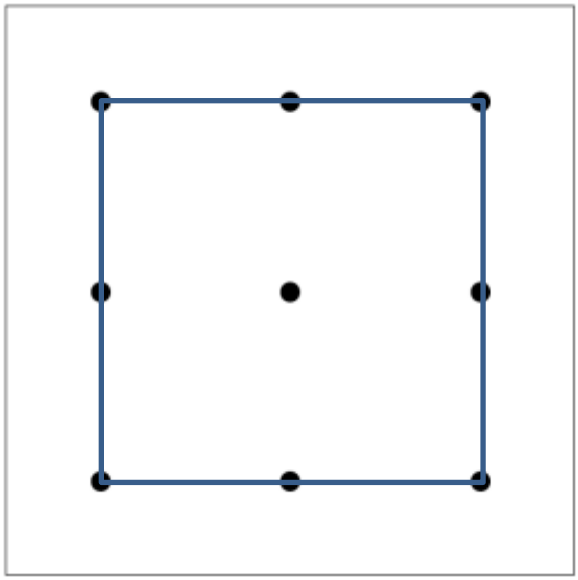

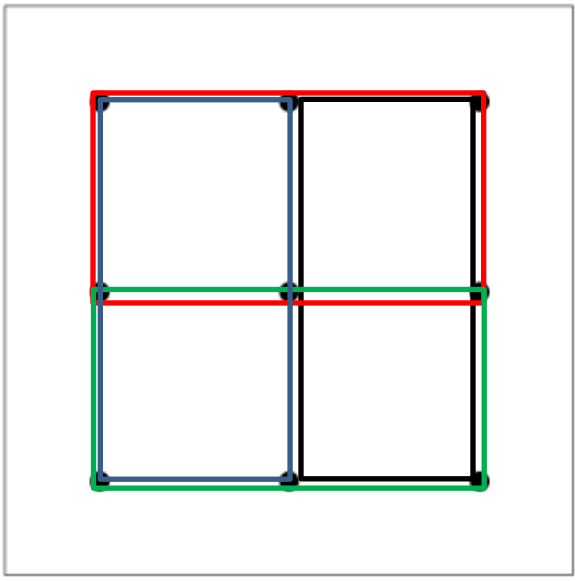

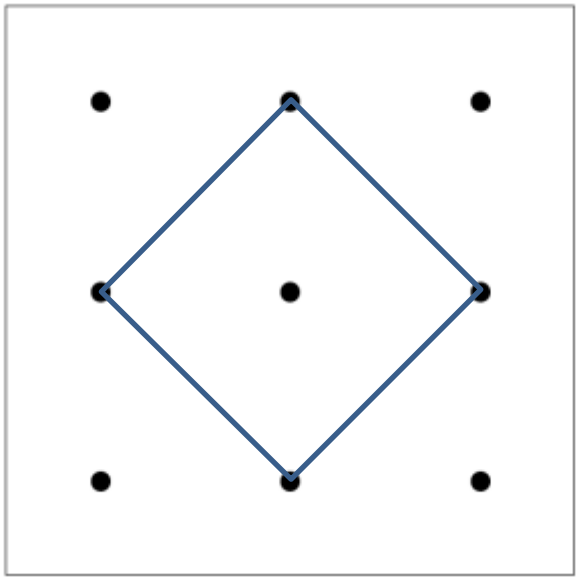

Rectangle	Number
1x1 square	4
2x1 and 1x2 rectangle	4
2x2 square	1
tilted square	1
TOTAL	10