Name Date

UNDERSTANDING MULTIPLICATION (ARRAYS) 1A

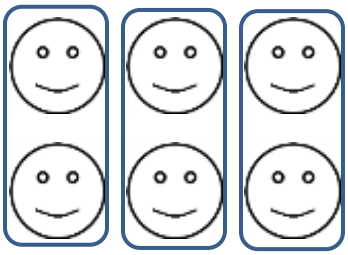

Example:

Look at the array below

This array can be thought of as a group of 2 objects repeated 3 times, or in other words 2 x 3. There are 6 faces in the array, so we have 2 x 3 = 6.

Change these arrays into multiplication sentences.

1)

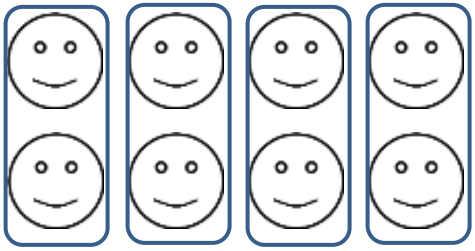

2 x 4 = ___

2)

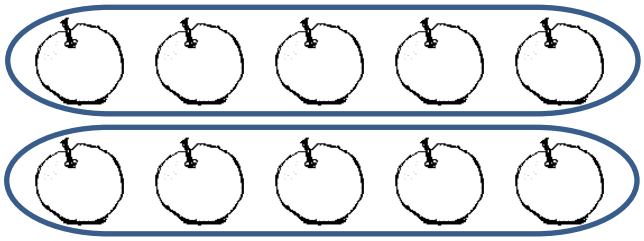

5 x ___ = ___

3)

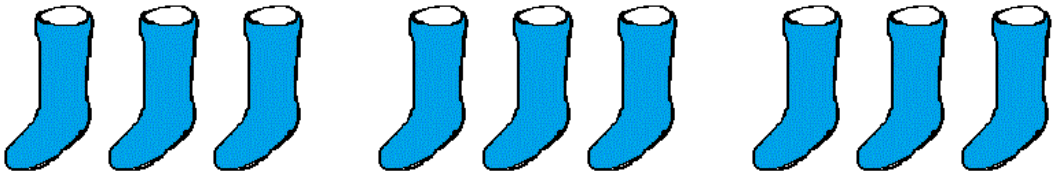

___ x ___ = ___

4)

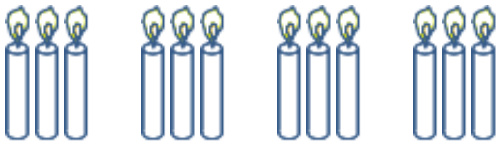

___ x ___ = ___

Name Date

UNDERSTANDING MULTIPLICATION (ARRAYS) SHEET 1A ANSWERS

1)

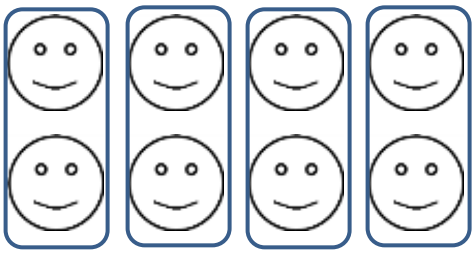

2 x 4 = 8

2)

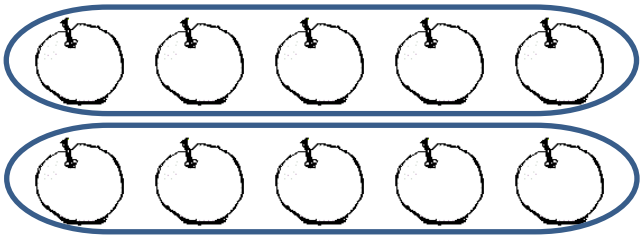

5 x 2 = 10

3)

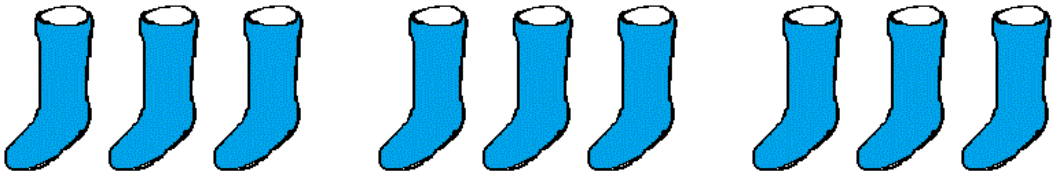

3 x 3 = 9

4)

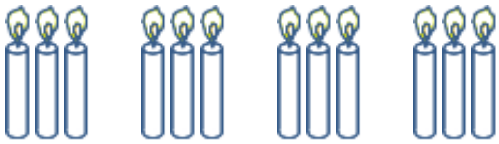

3 x 4 = 12