Name Date

Tyger's Money Square Challenge 2

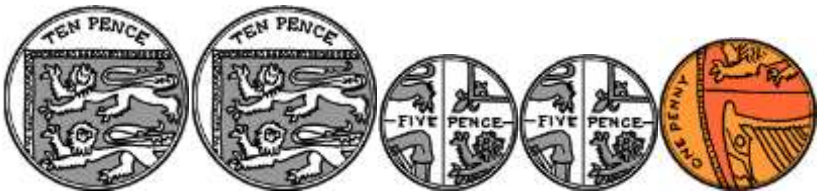

To complete this challenge, you need to use 2 ten pence coins, 2 five pence coins and a penny.

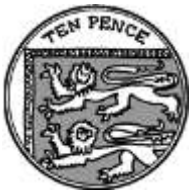			20p
	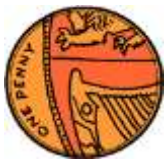		12p
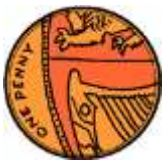		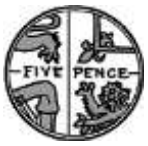	16p
21p	16p	11p	

In each square you need to place a coin so that the total at the end of each row or column is correct.

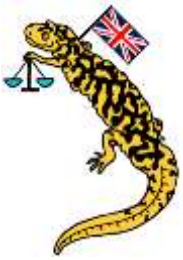

Free Math sheets, Math games and Math help
MATH-SALAMANDERS.COM

Name Date

Tyger's Money Square Challenge 2 Answers

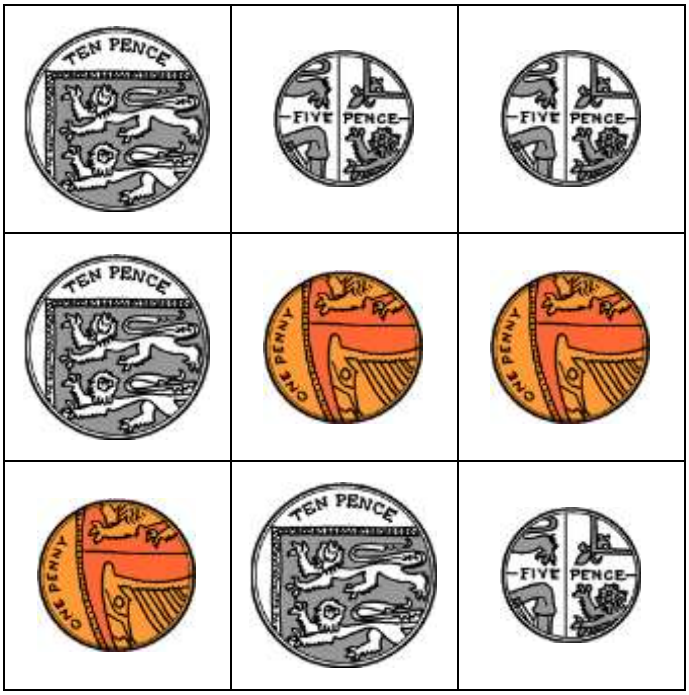

20p

12p

16p

21p 16p 11p