Name Date

Tyger's Money Square Challenge 2D

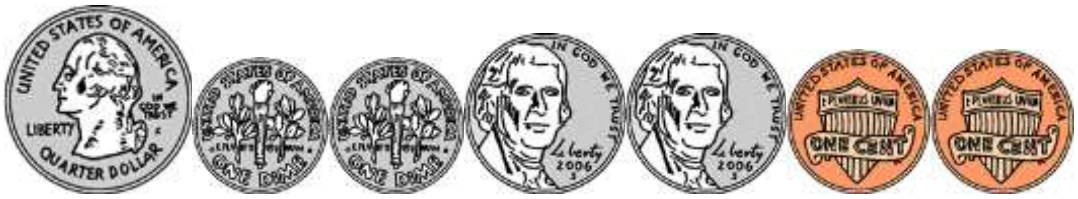

To complete this challenge, you need to use one quarter, 2 dimes, 2 nickels and 2 pennies.

		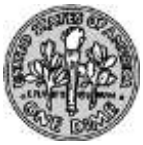	21¢
			36¢
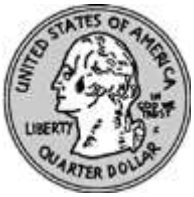			35¢
36¢	16¢	40¢	

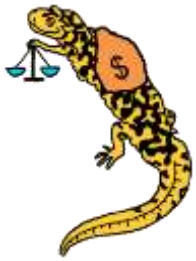

In each square you need to place a coin so that the total at the end of each row or column is correct.

Name Date

Tyger's Money Square
Challenge 2D ANSWERS

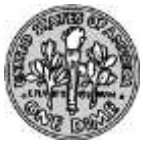	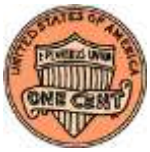	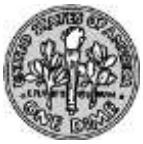	21¢
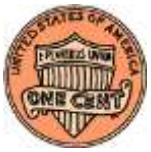	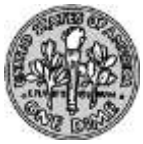	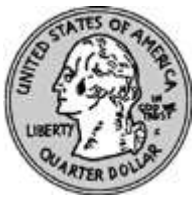	36¢
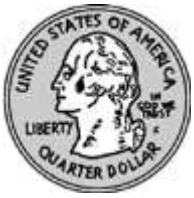	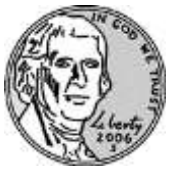	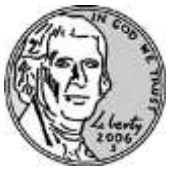	35¢

36¢ 16¢ 40¢