Name Date

Tyger's Money Square Challenge 2C

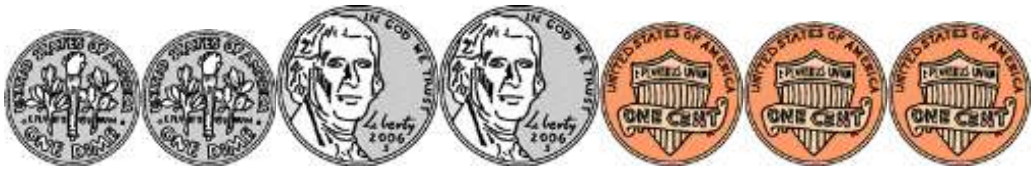

To complete this challenge, you need to use 2 dimes, 2 nickels and 3 pennies.

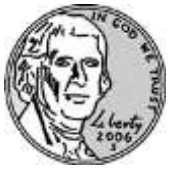			16¢
			12¢
		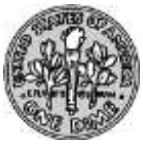	20¢
20¢	16¢	12¢	

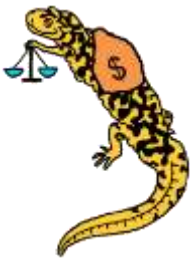

In each square you need to place a coin so that the total at the end of each row or column is correct.

Name Date

Tyger's Money Square
Challenge 2C ANSWERS

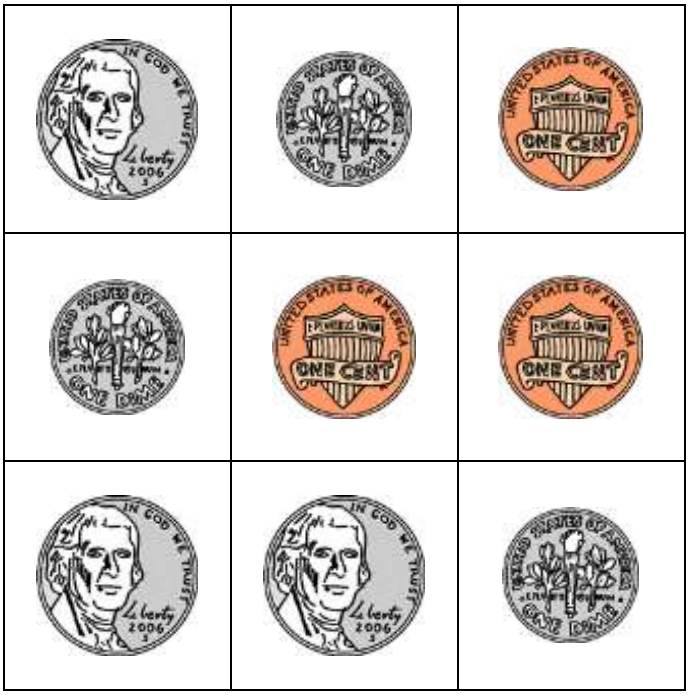

16¢

12¢

20¢

20¢ 16¢ 12¢