Name Date

# WHO HAS MOST? TO $2 SHEET 2

Use the correct symbol: >, < or = to show whether Newton or Quadra has the most money.

| Newton 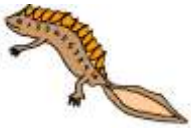 | Symbol | Quadra 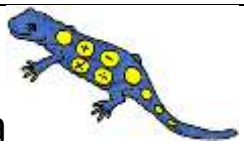 |
|---|---|---|
| 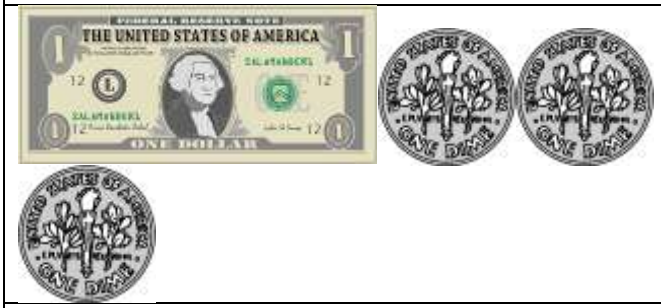 | > | 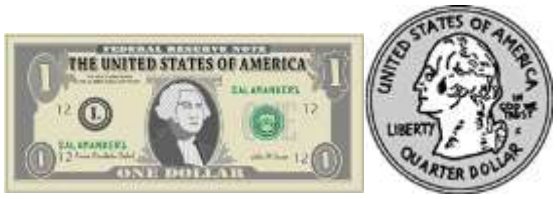 |
| 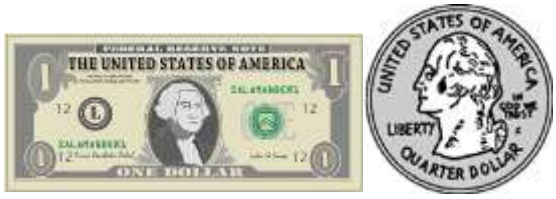 | | 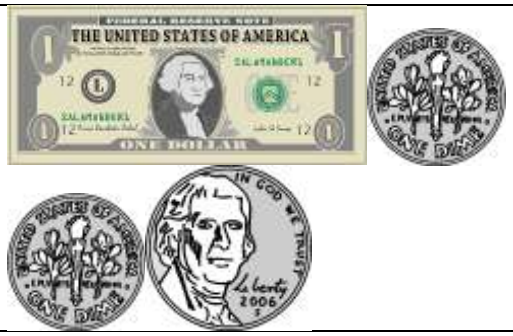 |
| 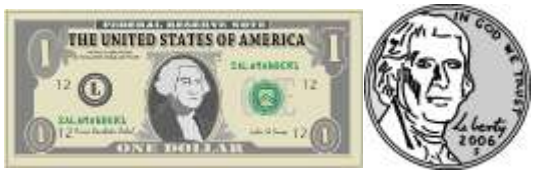 | | 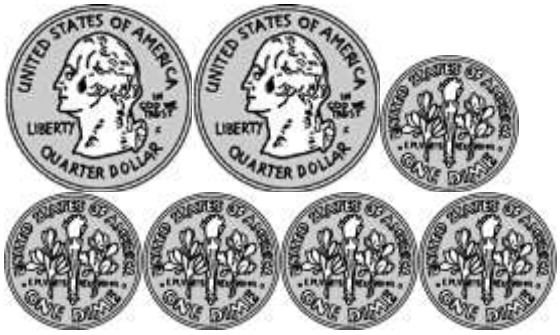 |
| 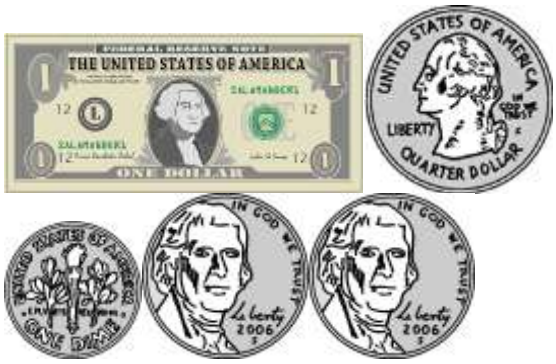 | | 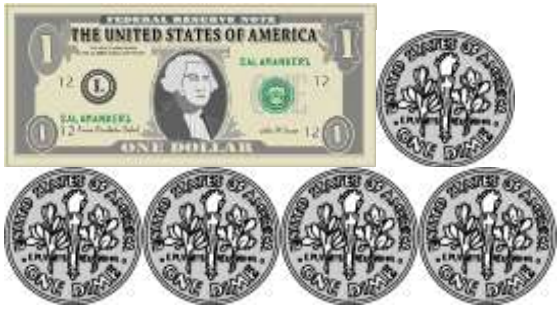 |

Name Date

# WHO HAS MOST? TO $2 SHEET 2 ANSWERS

| Newton | Symbol | Quadra |
|---|---|---|
| 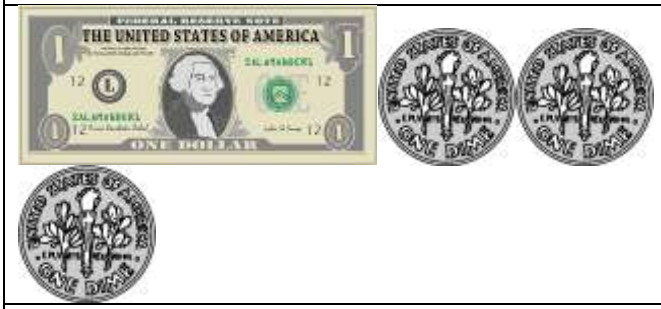 | > | 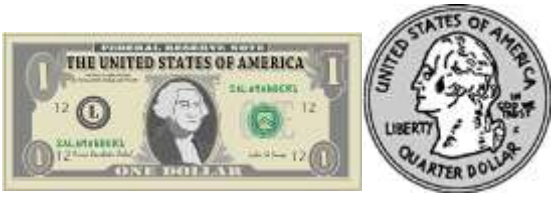 |
| 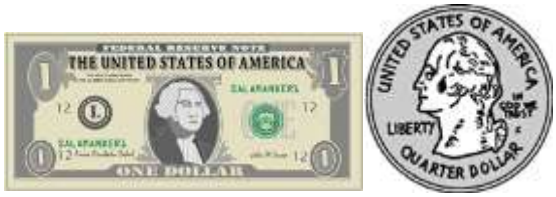 | = | 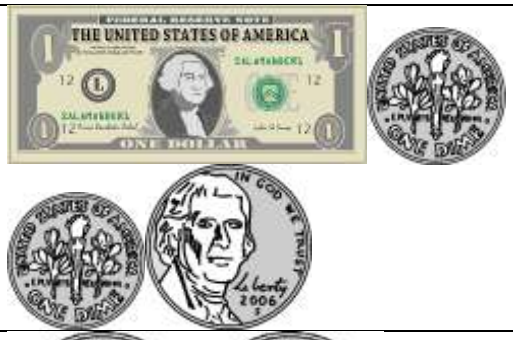 |
| 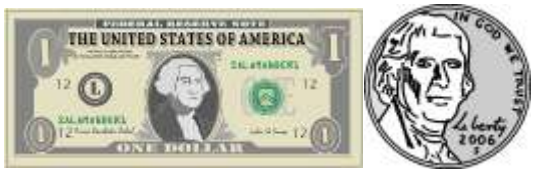 | > | 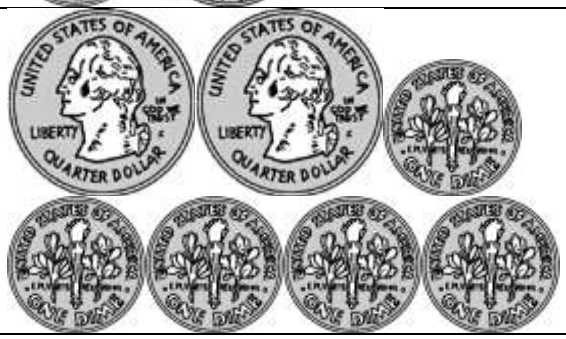 |
| 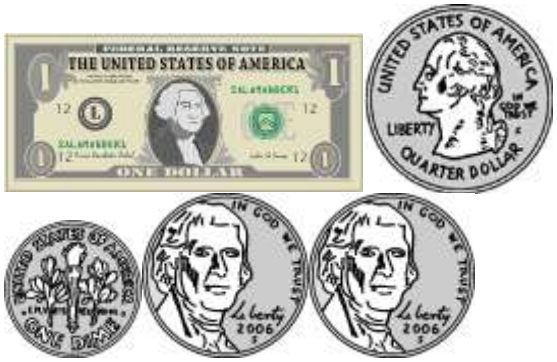 | < | 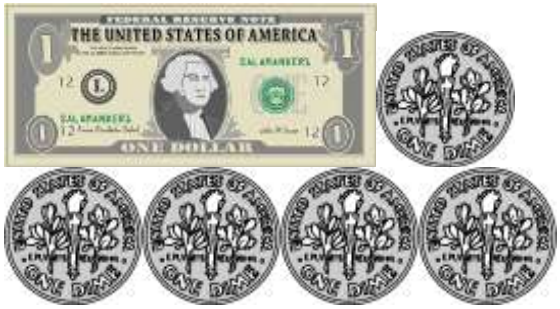 |