Name Date

COUNT THE COINS TO $2 SHEET 2

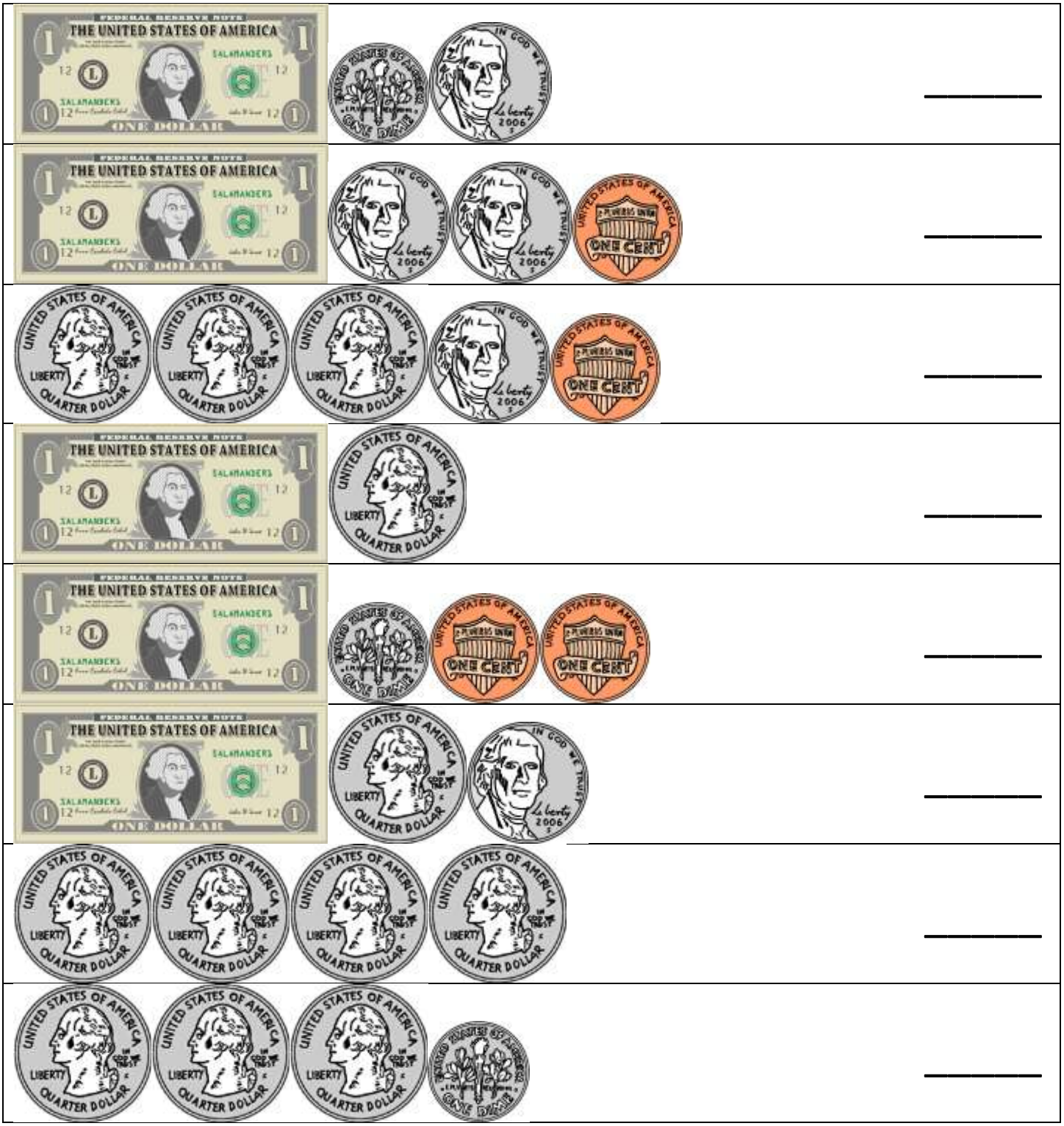

Write the total amount of money at the end of each row.

Name Date

COUNT THE COINS TO $2 SHEET 2 ANSWERS

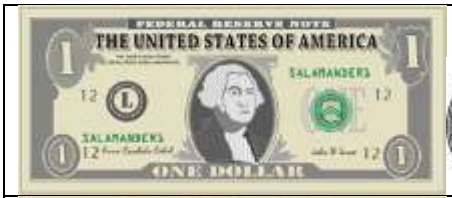
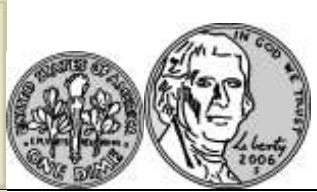

$1.15

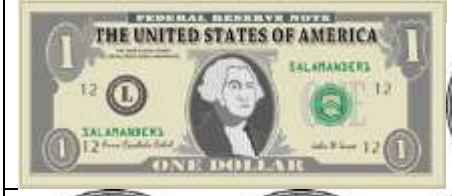
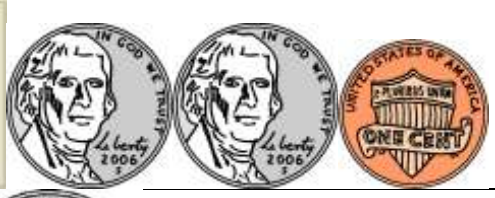

$1.11

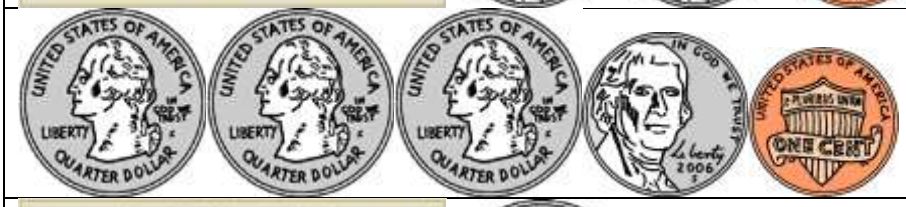

81¢

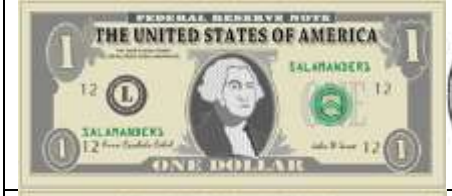
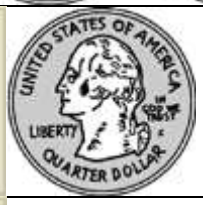

$1.25

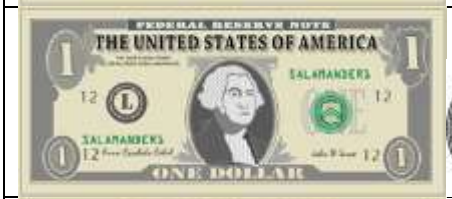
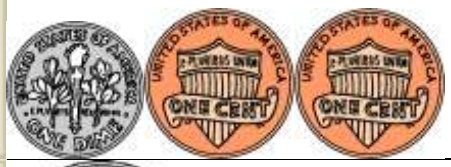

$1.12

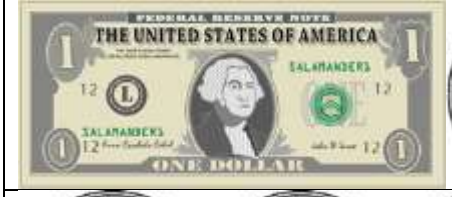
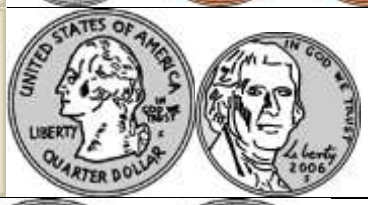

$1.30

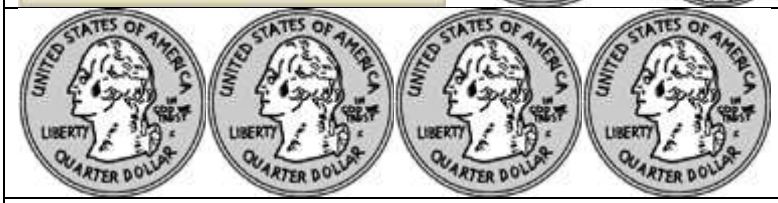

$1

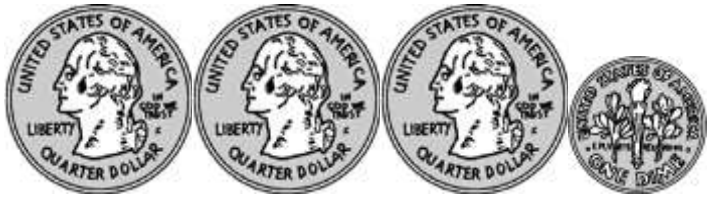

85¢