Name Date

COUNT THE COINS TO $2 SHEET 1

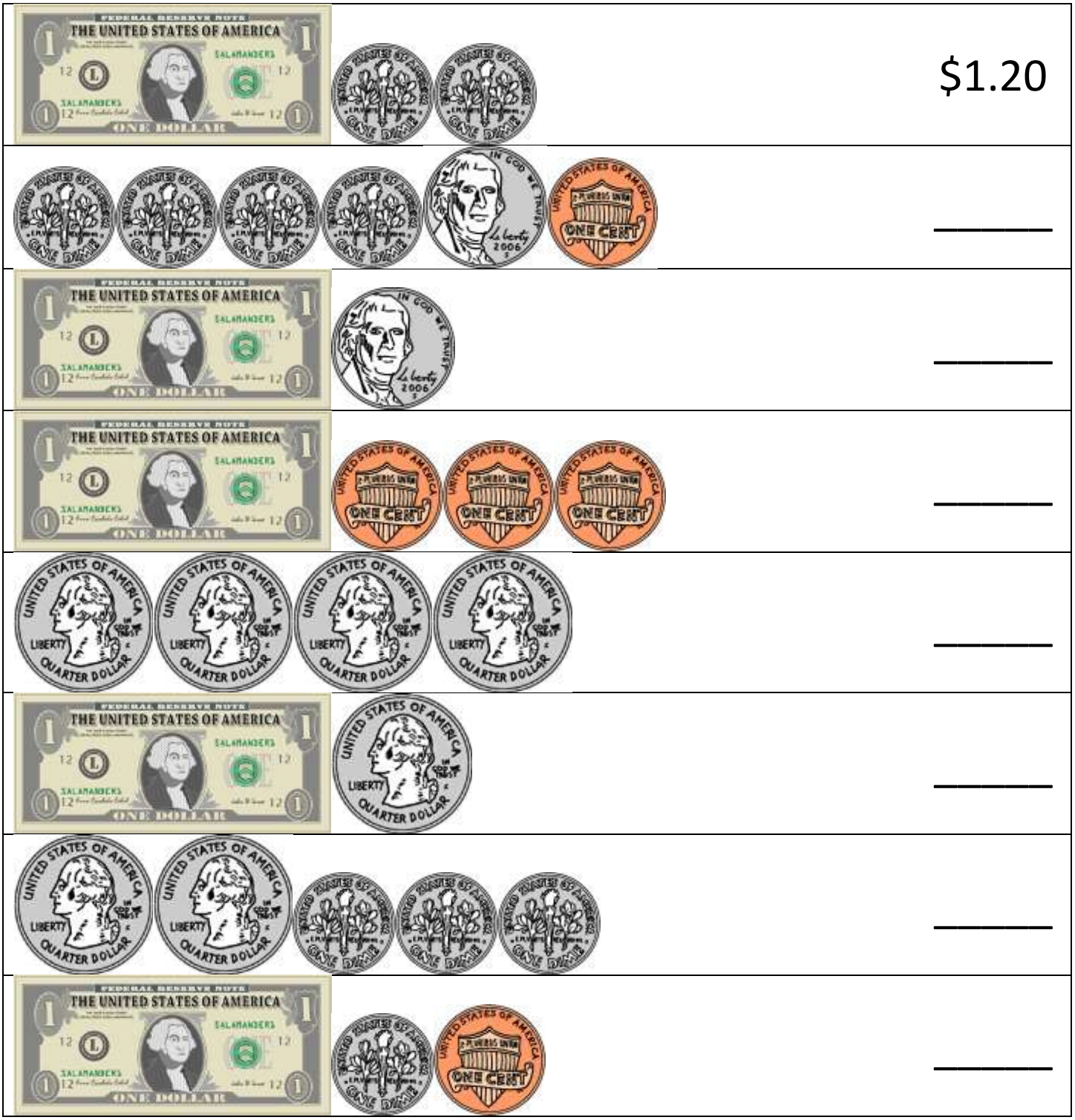

Write the total amount of money at the end of each row.

	$1.20
	_____
	_____
	_____
	_____
	_____
	_____

Name Date

COUNT THE COINS TO $2 SHEET 1 ANSWERS

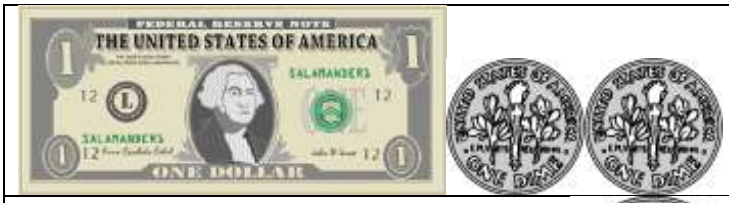	$1.20
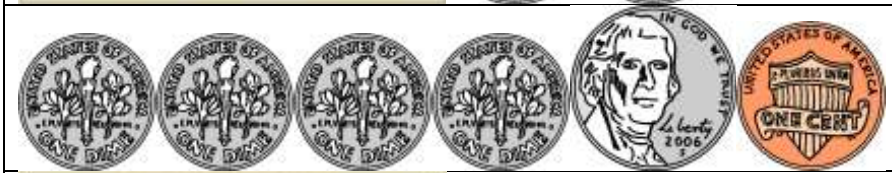	46¢
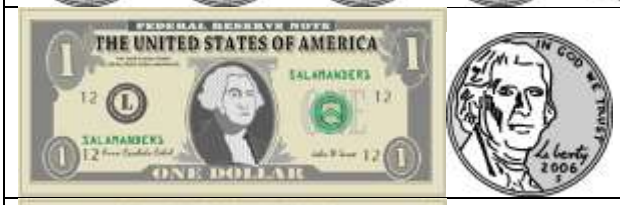	$1.05
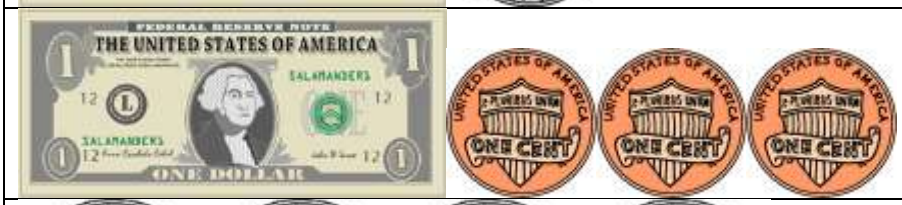	$1.03
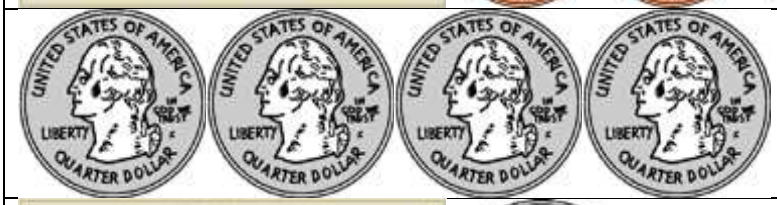	$1
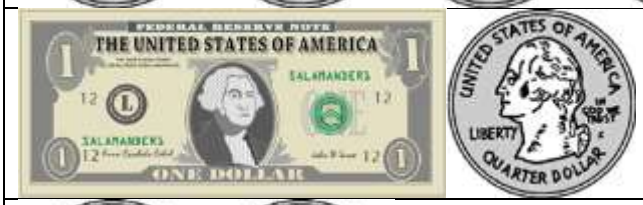	$1.25
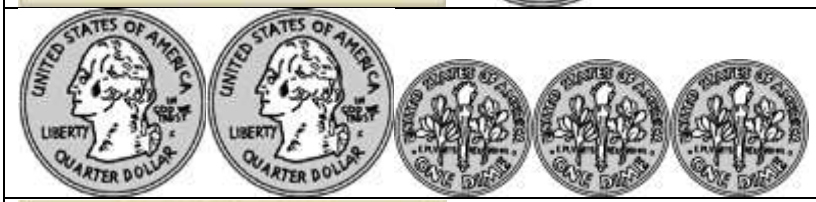	80¢
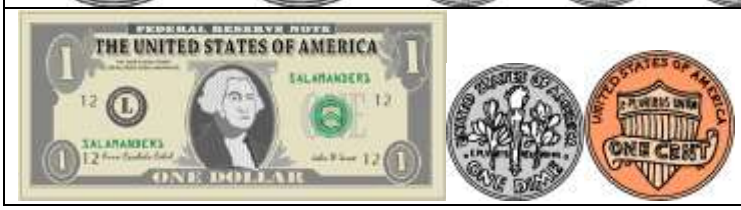	$1.11