Name Date

WHO HAS MOST? TO $10 SHEET 3

Find out how much money each Salamander has, and then work out who has the most money.

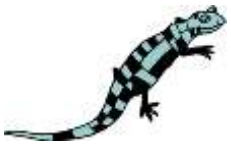

Frazer

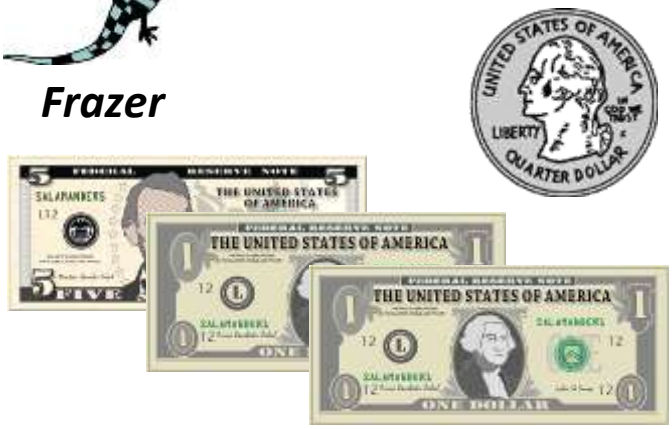

Amount _____

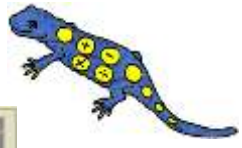

Quadra

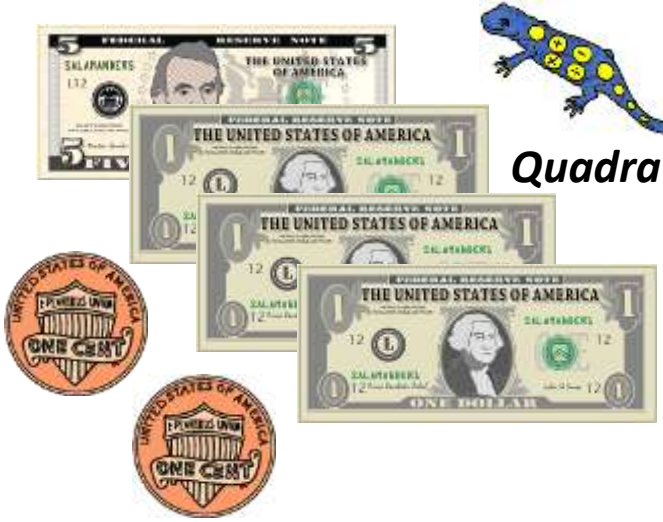

Amount _____

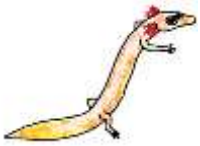

Captain

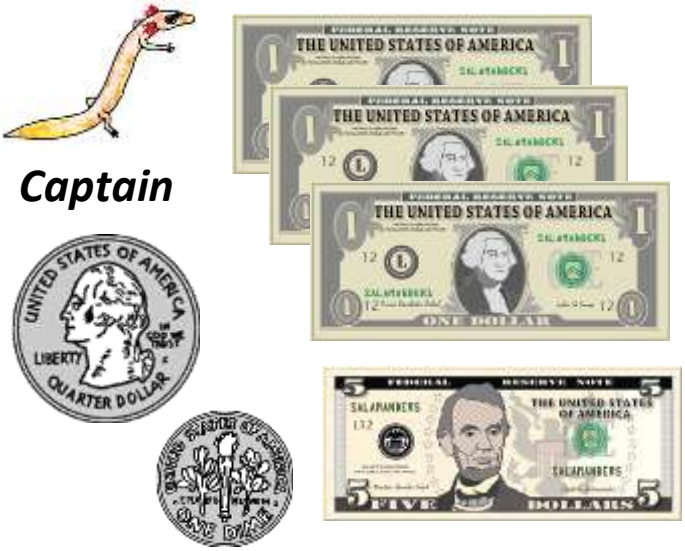

Amount _____

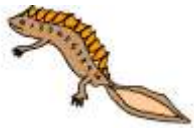

Newton

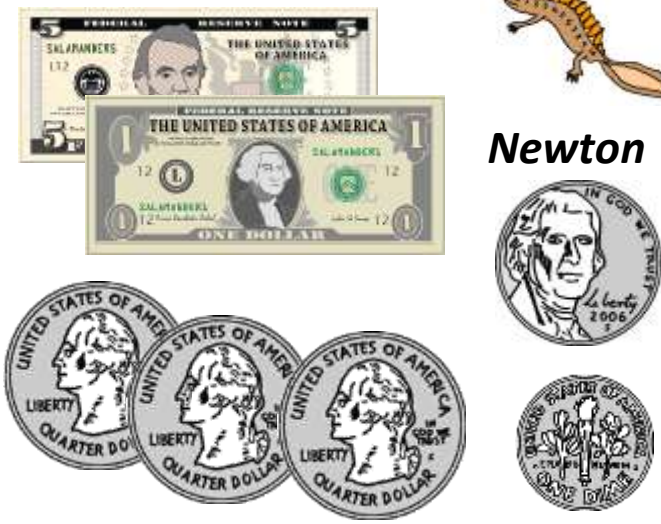

Amount _____

Who has the most money? _____

Name Date

WHO HAS MOST? TO $10 SHEET 3 ANSWERS

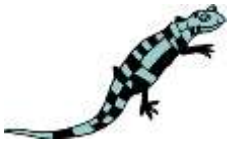

Frazer

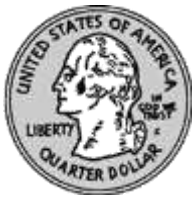

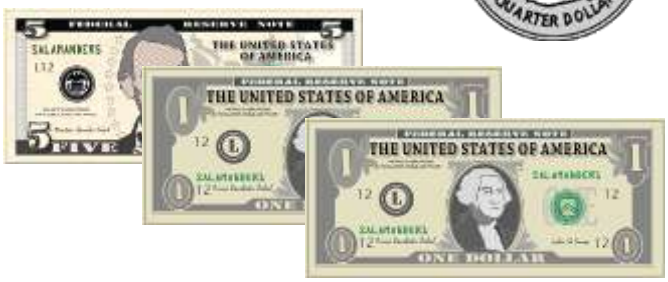

Amount $7.25

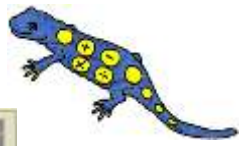

Quadra

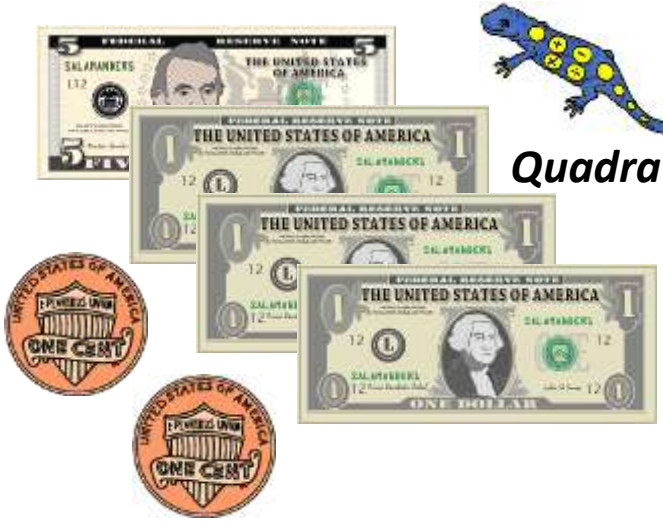

Amount $8.02

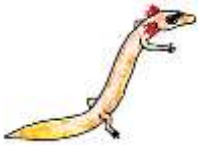

Captain

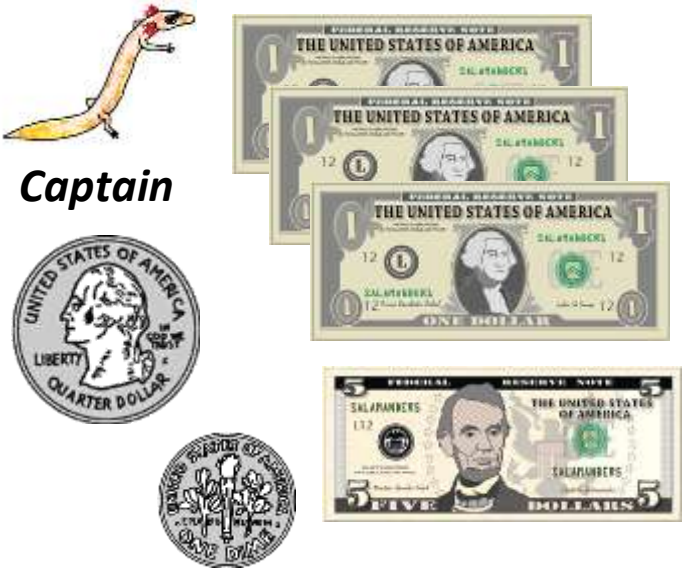

Amount $8.35

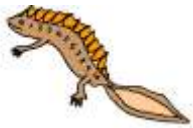

Newton

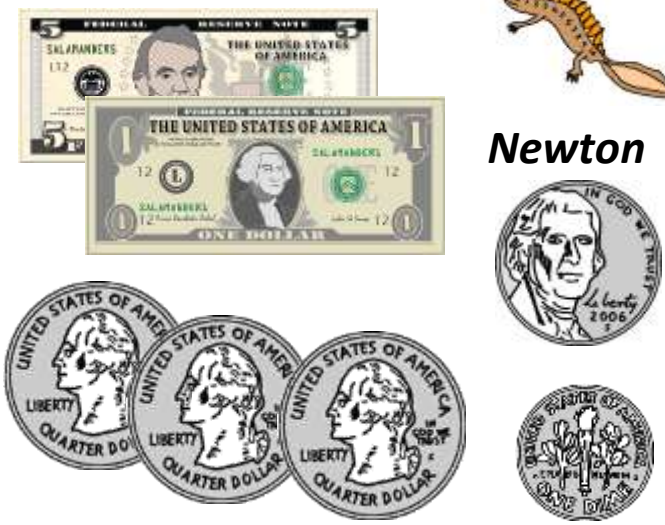

Amount $6.90

Who has the most money? **Captain**