Name Date

WHO HAS MOST? TO $10 SHEET 2

Find out how much money each Salamander has, and then work out who has the most money.

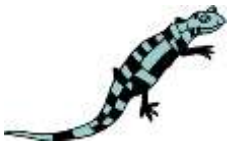

Frazer

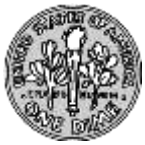

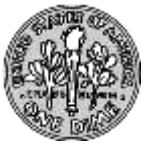

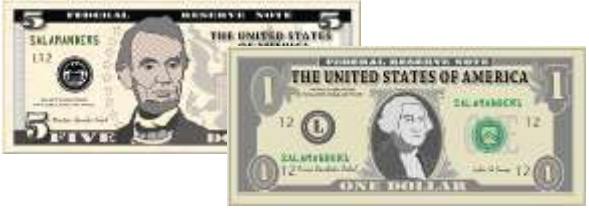

Amount _____

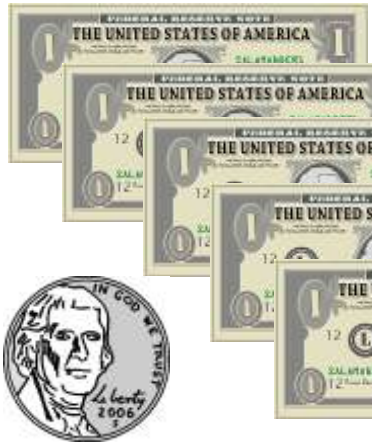

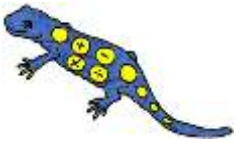

Quadra

Amount _____

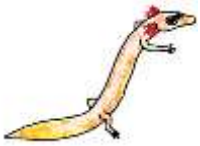

Captain

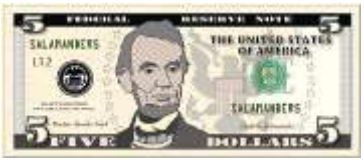

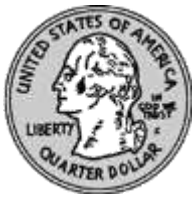

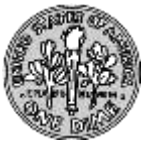

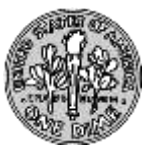

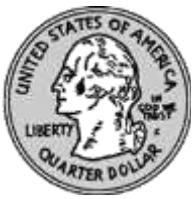

Amount _____

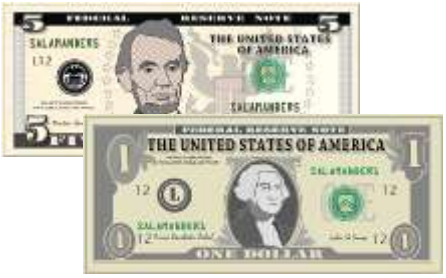

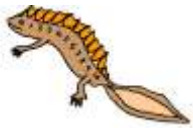

Newton

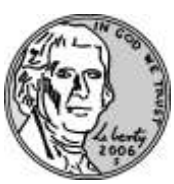

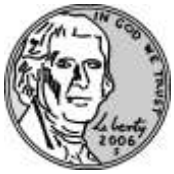

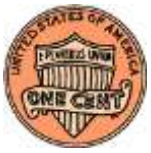

Amount _____

Who has the most money? _____

Name Date

WHO HAS MOST? TO $10 SHEET 2 ANSWERS

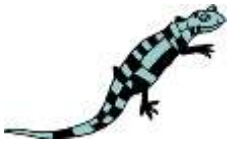

Frazer

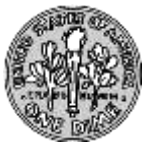

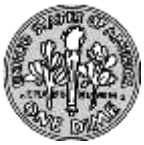

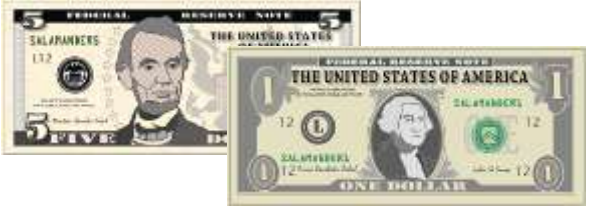

Amount $6.20

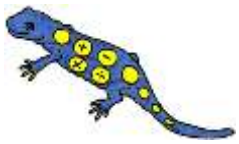

Quadra

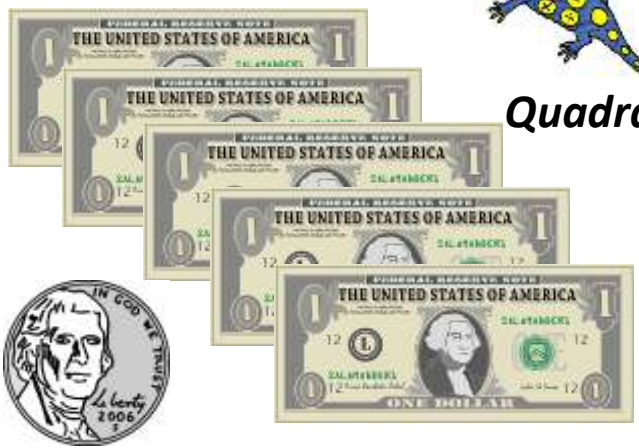

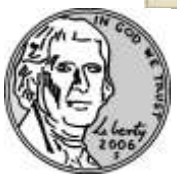

Amount $5.05

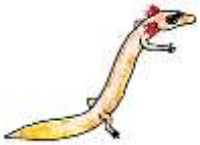

Captain

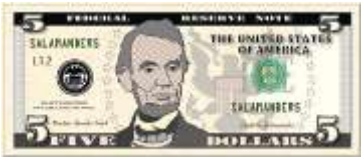

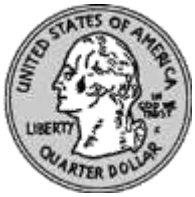

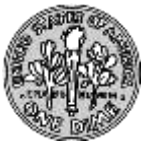

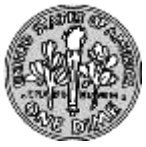

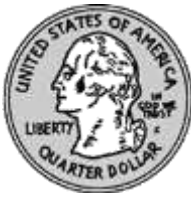

Amount $5.70

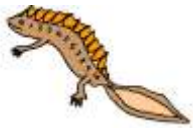

Newton

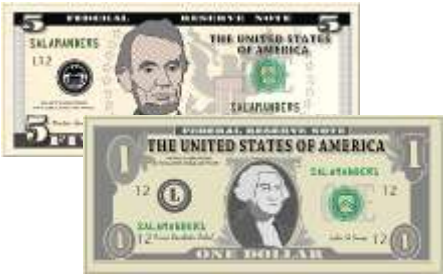

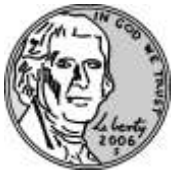

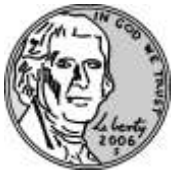

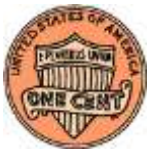

Amount $6.11

Who has the most money? **Frazer**