Name Date

WHO HAS MOST? TO $10 SHEET 1

Work out how much money is in each box, then use the correct symbol: >, < or = to show whether Newton or Quadra has the most money.

Newton 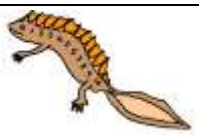	Symbol	Quadra 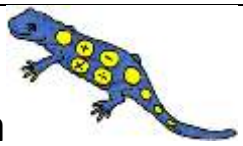
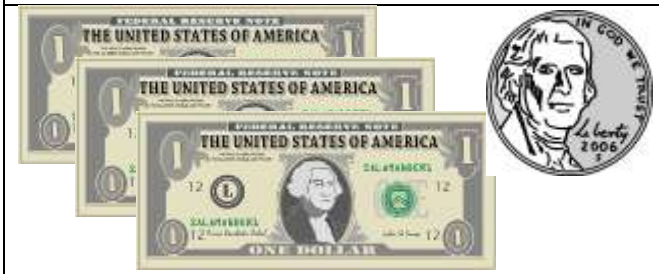 $3.05	>	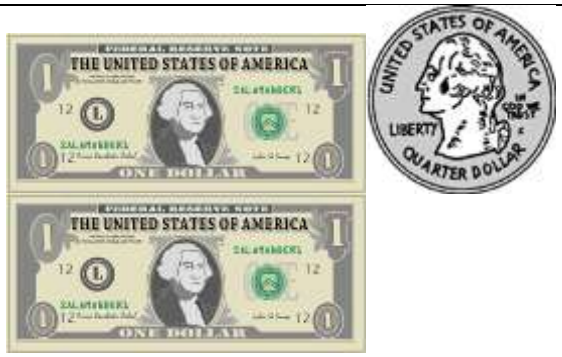 $2.25
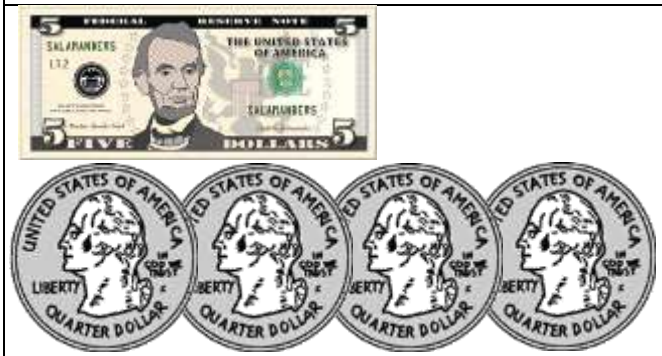		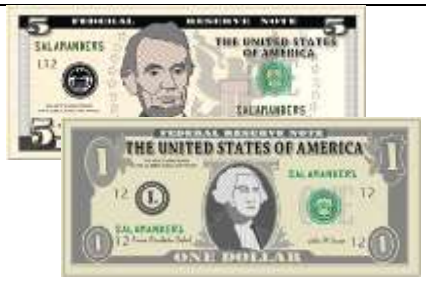
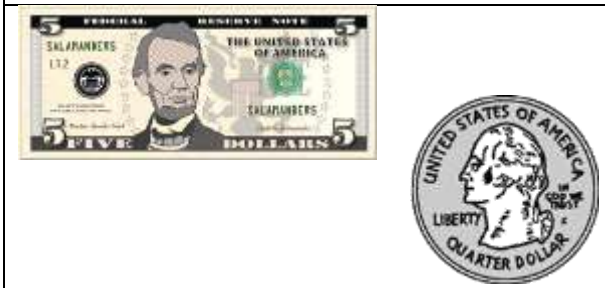		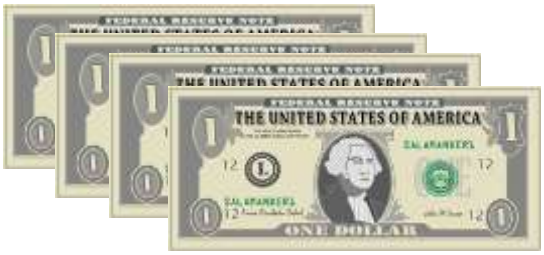
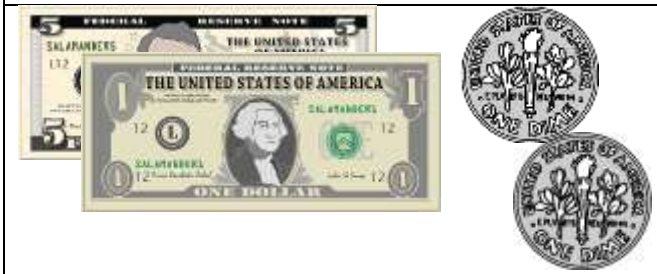		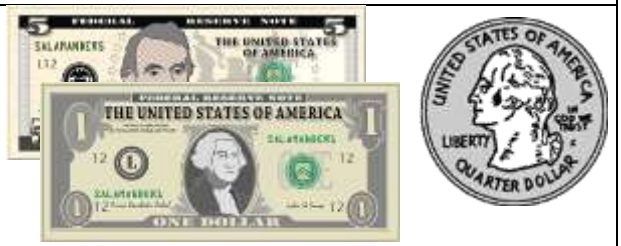

Name Date

WHO HAS MOST? TO $10 SHEET 1 ANSWERS

Newton 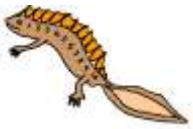	Symbol	Quadra 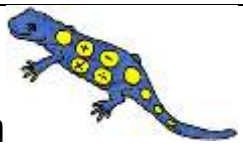
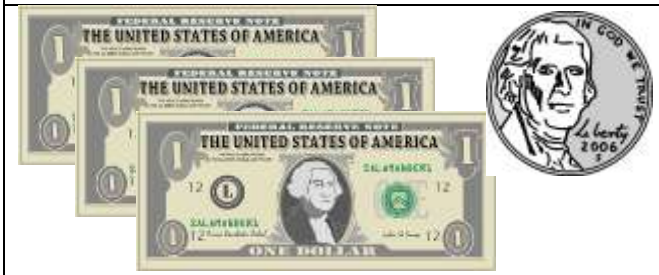 $3.05	>	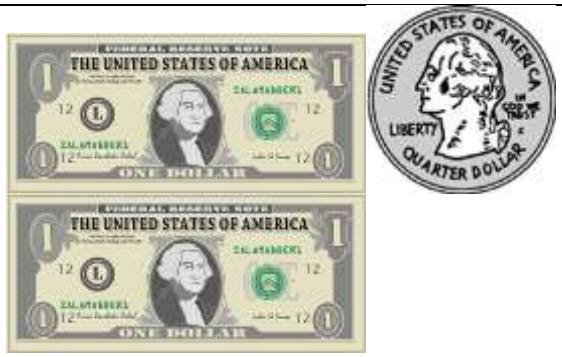 $2.25
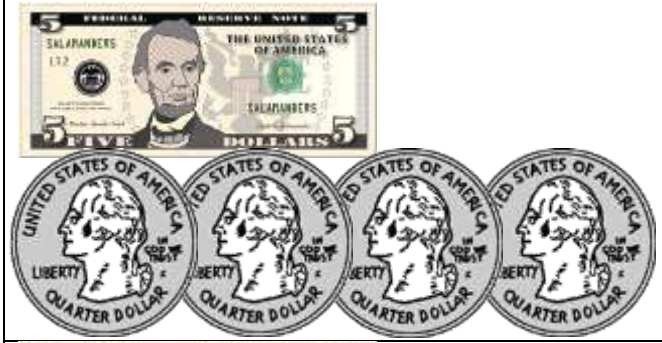	=	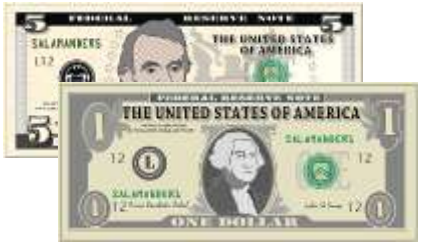
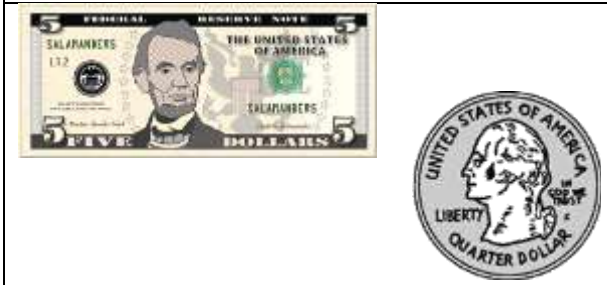	>	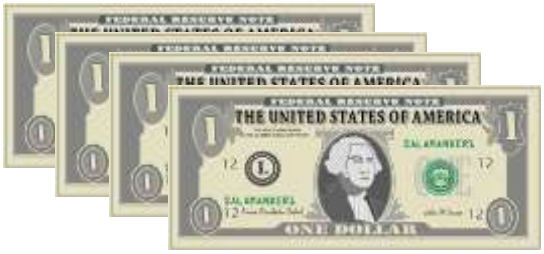
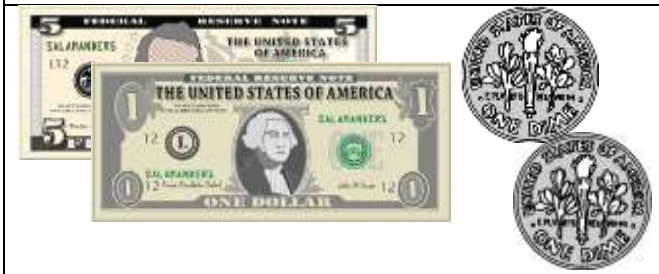	<	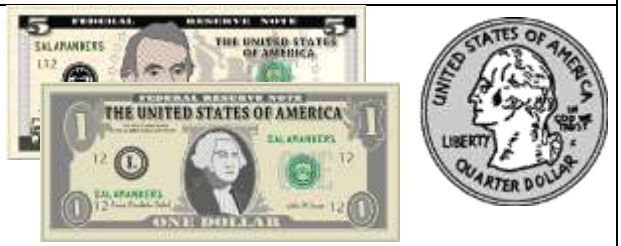