Name Date

COUNT THE MONEY TO $10 SHEET 3

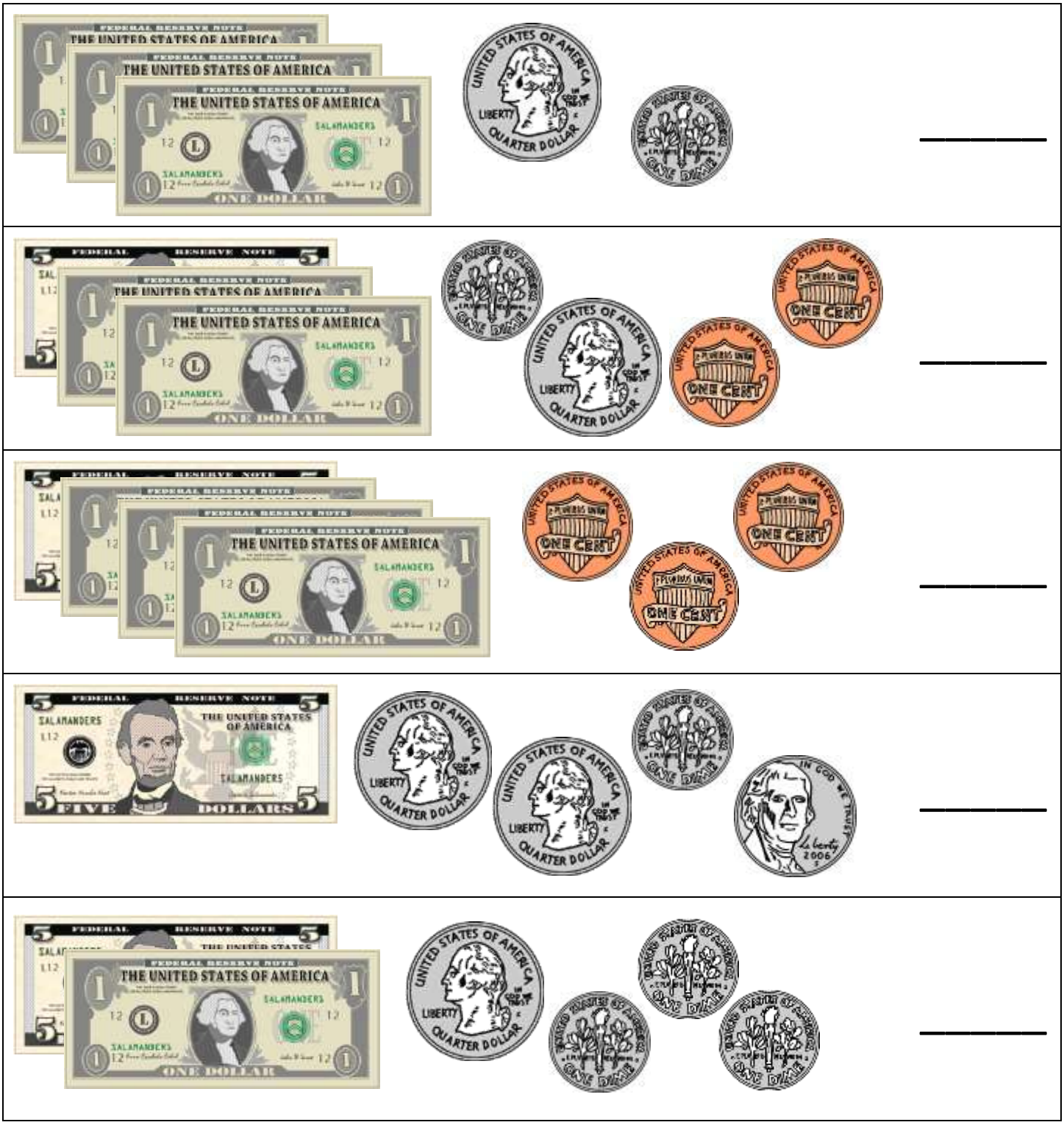

Write the total amount of money at the end of each row.

Name Date

COUNT THE MONEY TO $10 SHEET 3 ANSWERS

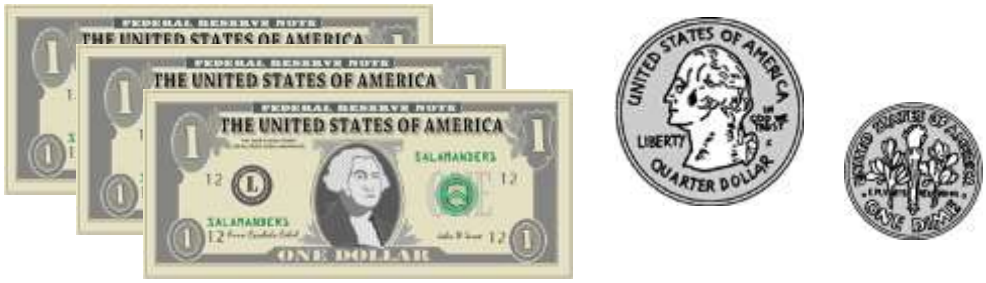

$3.35

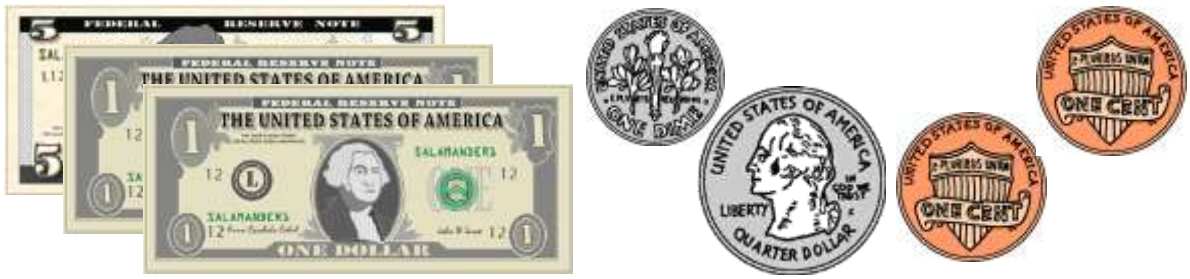

$7.37

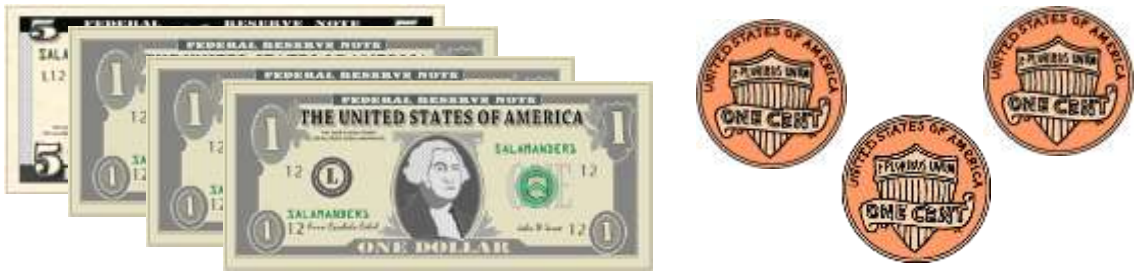

$8.03

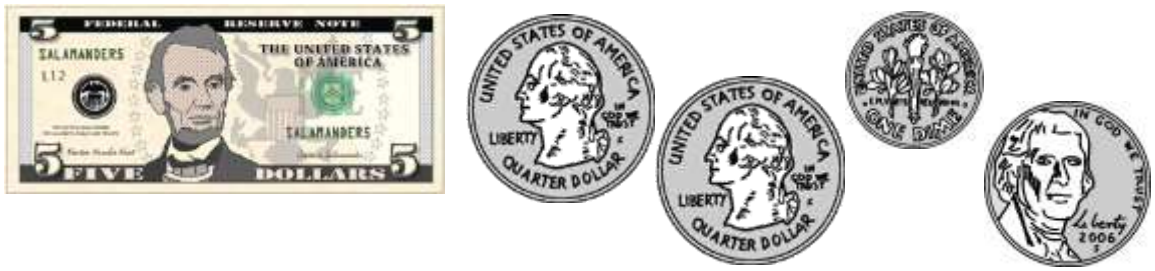

$5.65

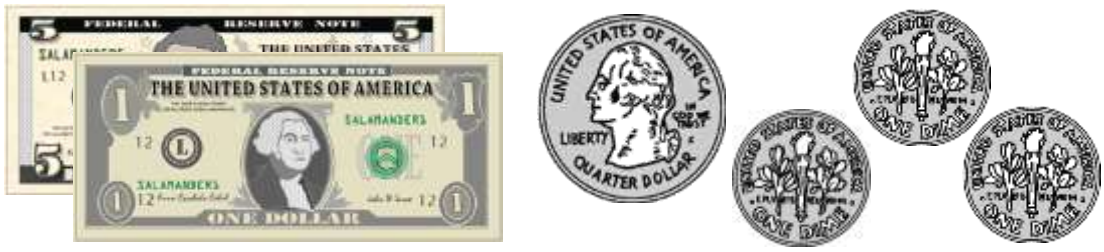

$6.55