Name Date

WHO HAS MOST? TO $1 SHEET 2

Use the correct symbol: >, < or = to show whether Newton or Quadra has the most money.

Newton 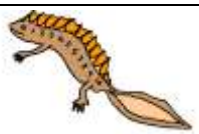	Symbol	Quadra 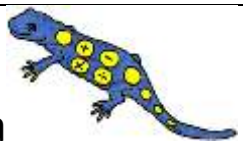
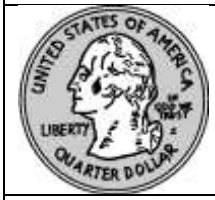	>	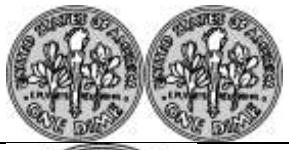
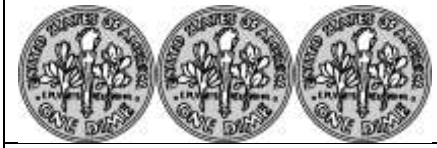		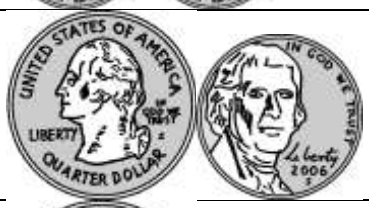
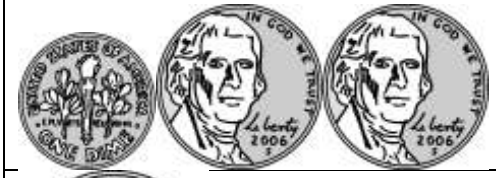		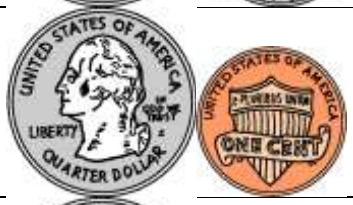
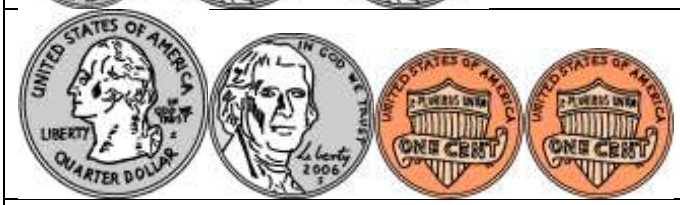		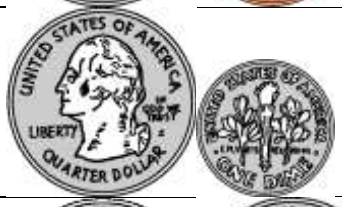
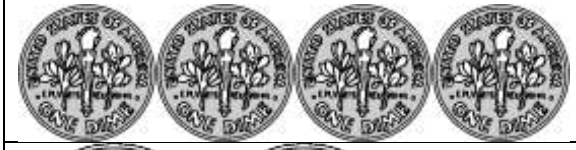		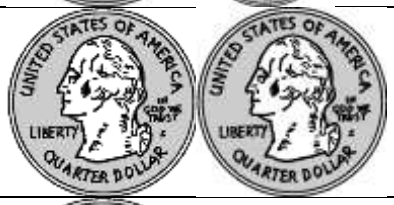
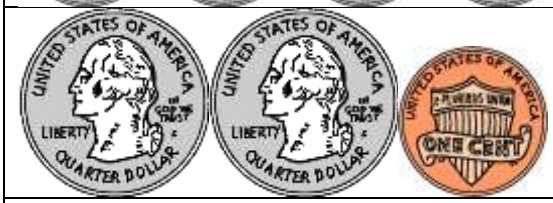		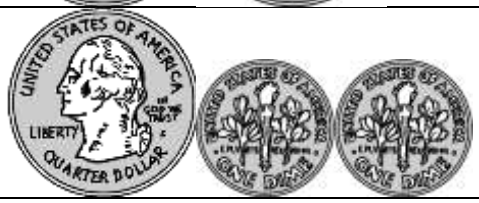
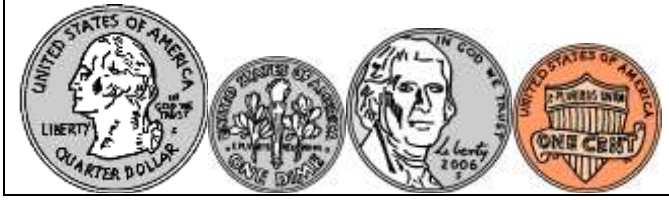		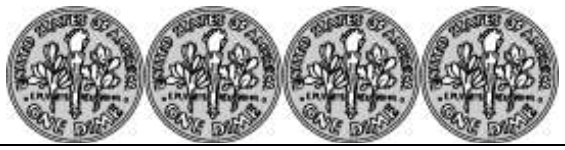

Name Date

WHO HAS MOST? TO $1 SHEET 2 ANSWERS

Newton	Symbol	Quadra
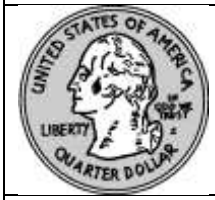	>	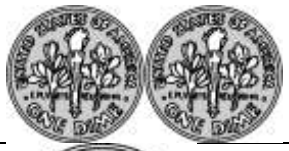
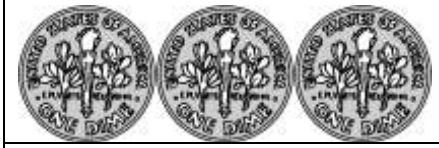	=	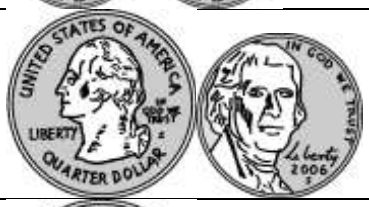
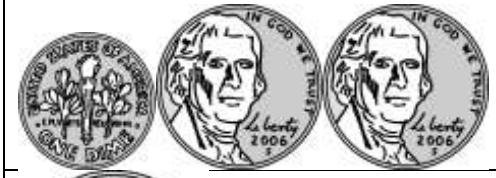	<	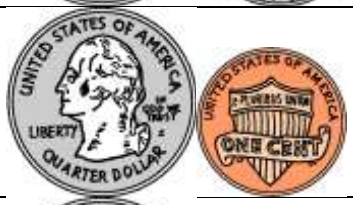
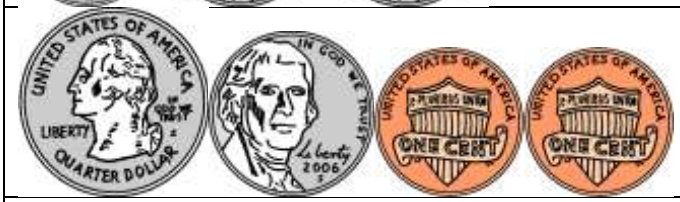	<	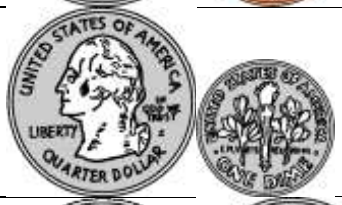
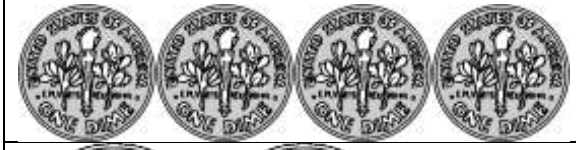	<	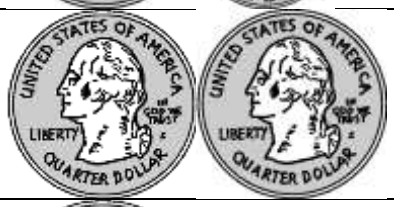
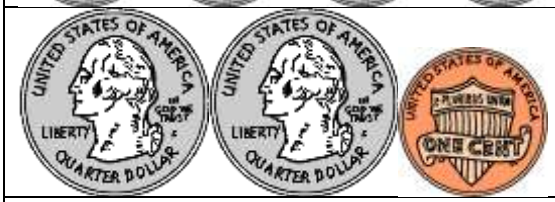	>	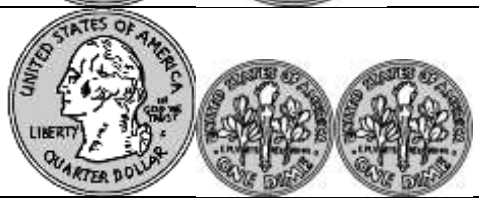
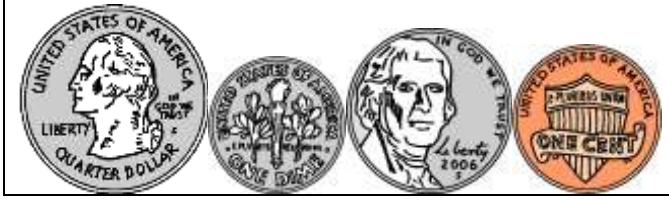	>	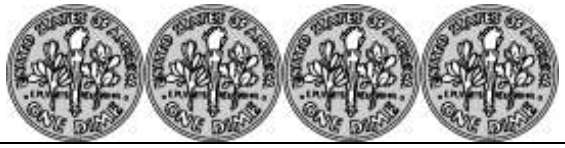