Name Date

COUNT THE COINS TO $1 SHEET 4

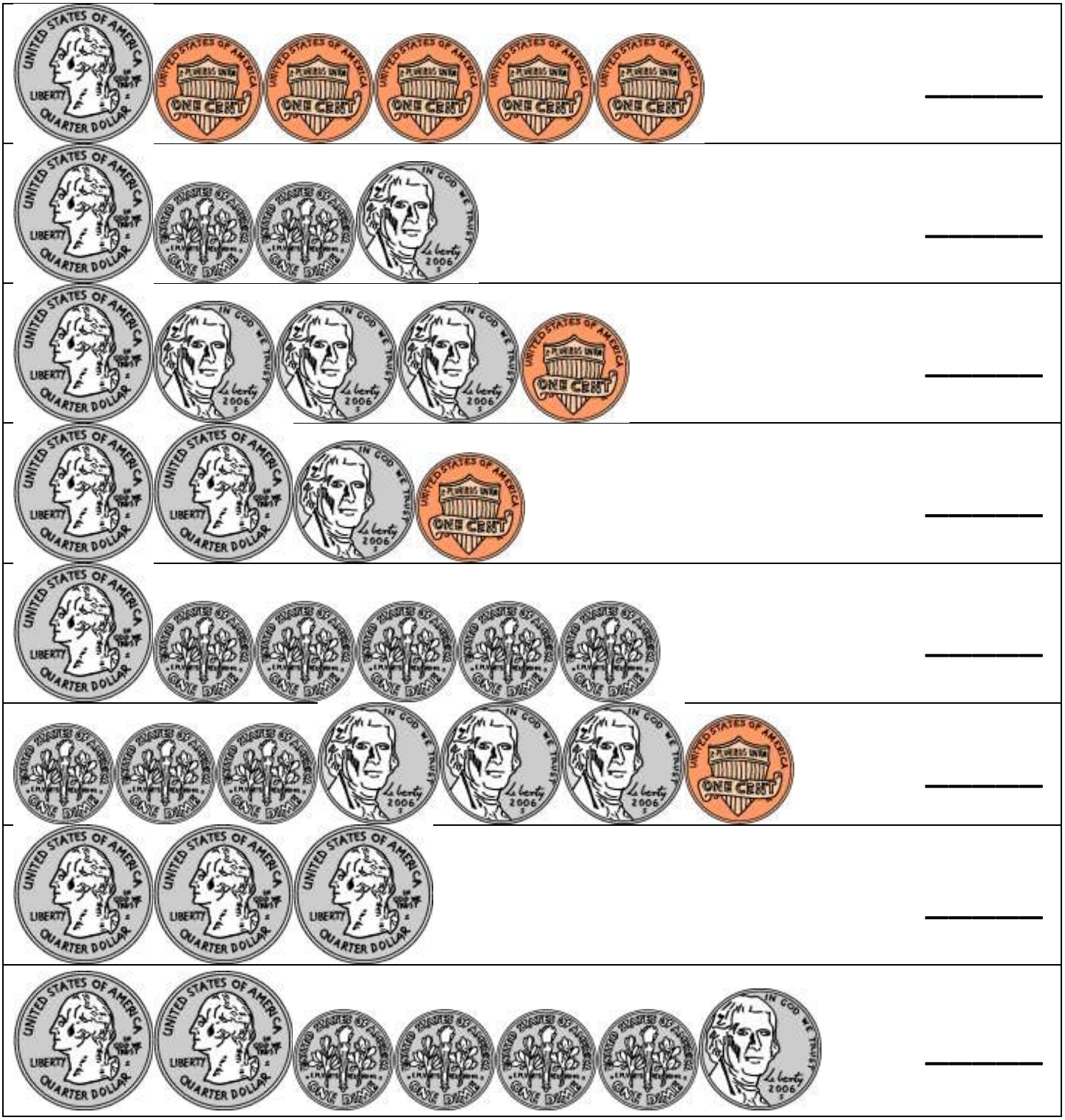

Write the total amount of money at the end of each row.

_____

_____

_____

_____

_____

_____

_____

Name Date

COUNT THE COINS TO $1 SHEET 4 ANSWERS

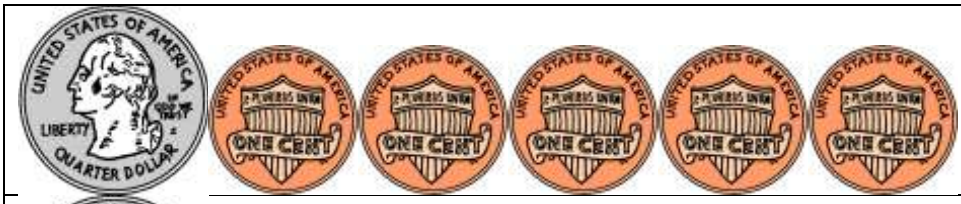

30¢

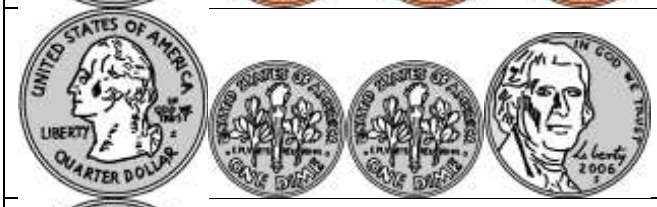

50¢

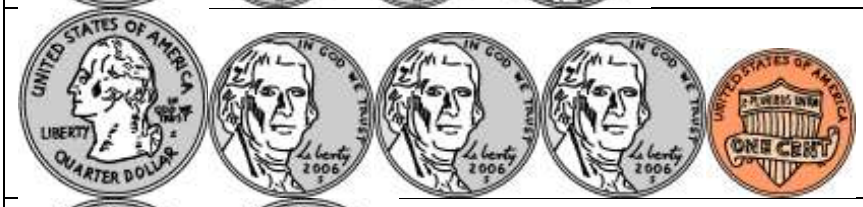

41¢

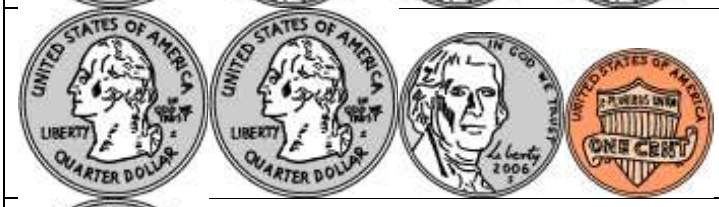

56¢

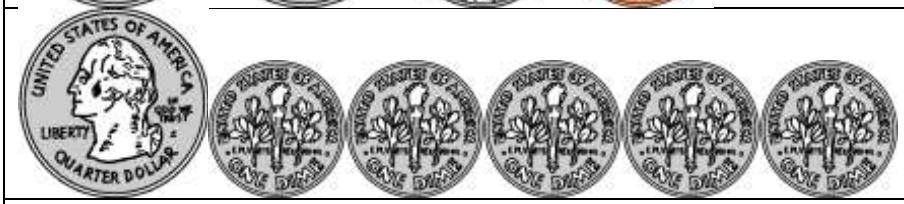

75¢

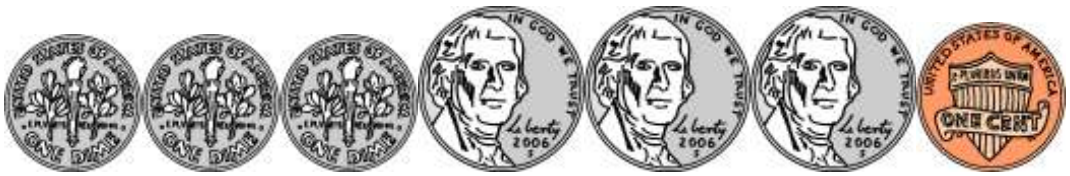

46¢

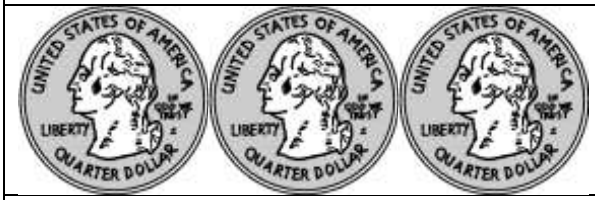

75¢

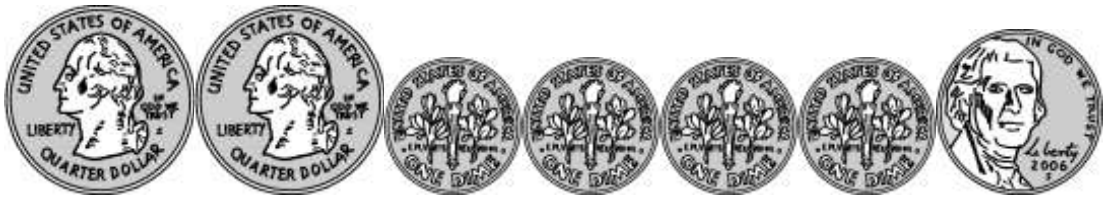

95¢