Name Date

COUNT THE COINS TO $1 SHEET 3

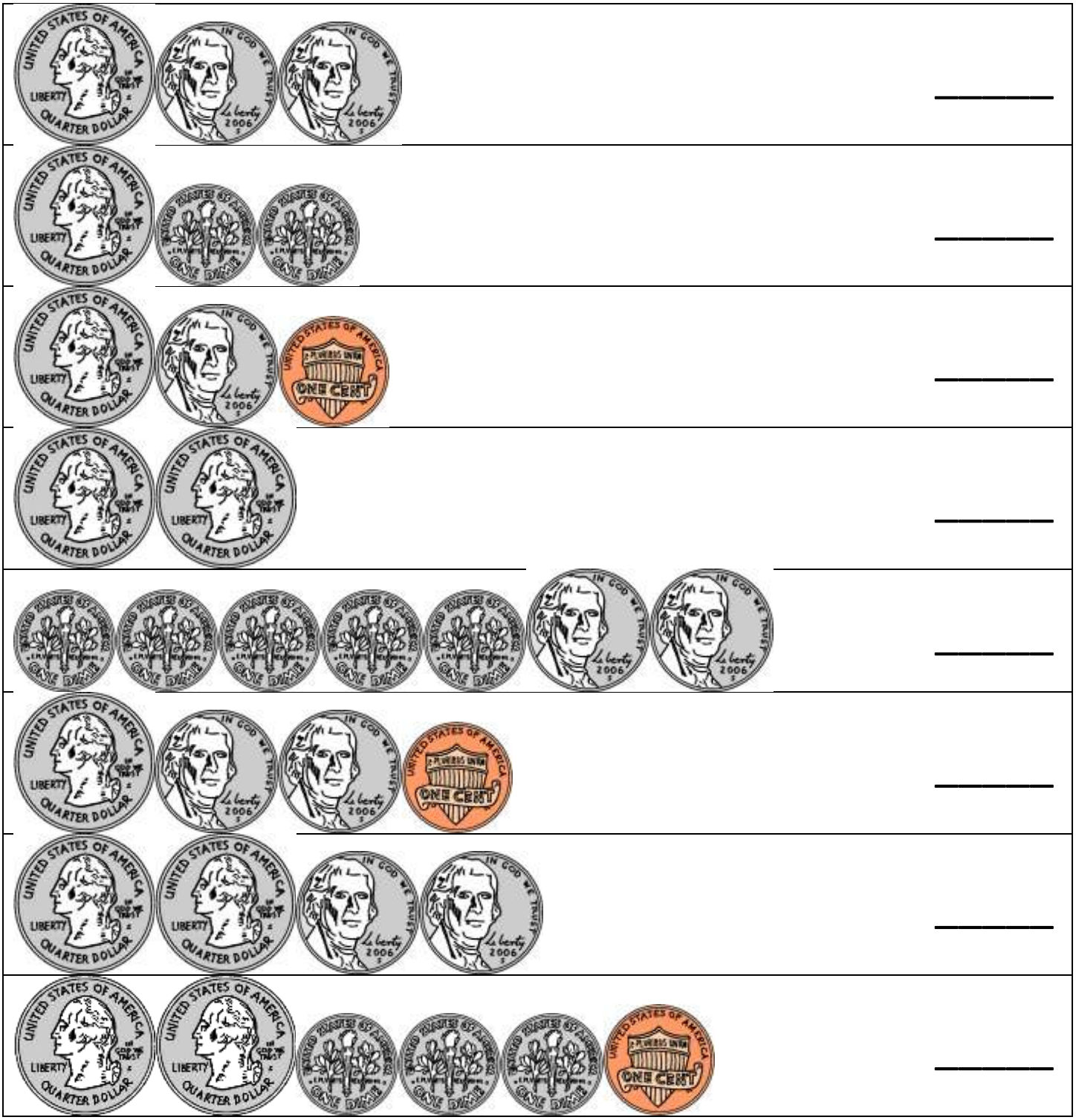

Write the total amount of money at the end of each row.

Name Date

COUNT THE COINS TO $1 SHEET 3 ANSWERS

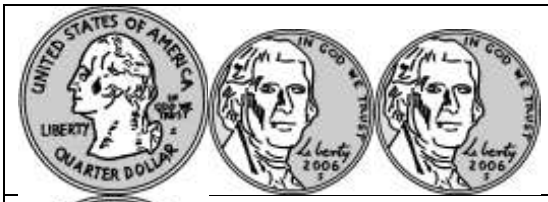	35¢
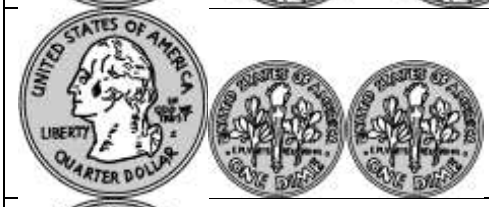	45¢
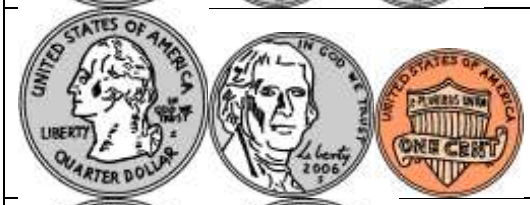	31¢
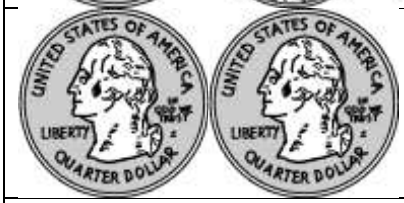	50¢
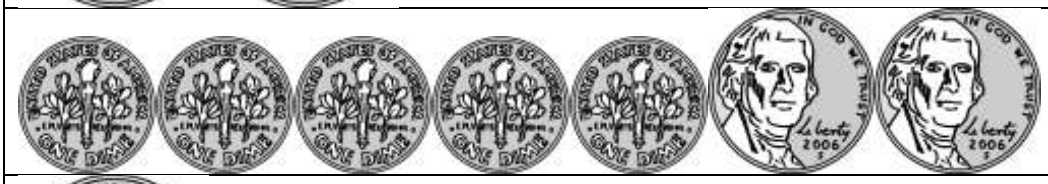	60¢
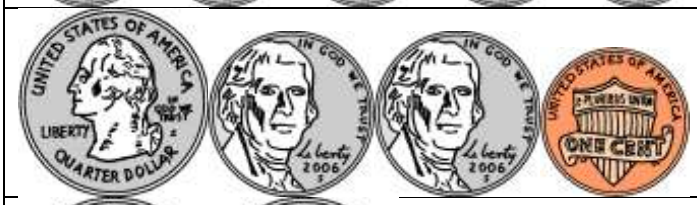	36¢
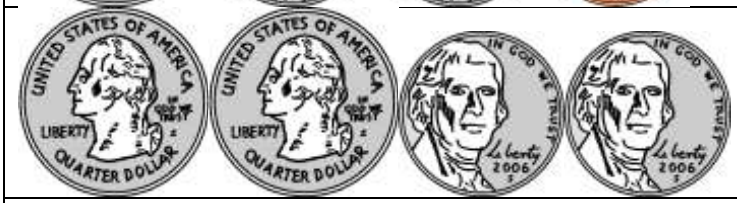	60¢
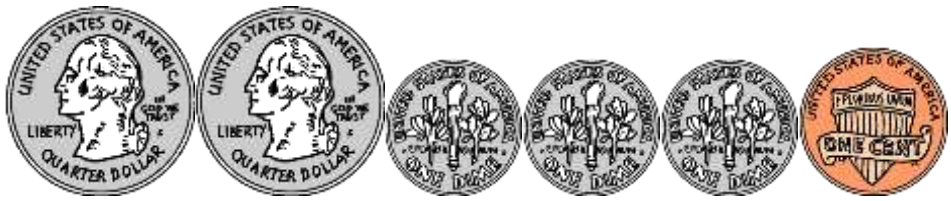	81¢