Name Date

COUNT THE COINS TO $1 SHEET 2

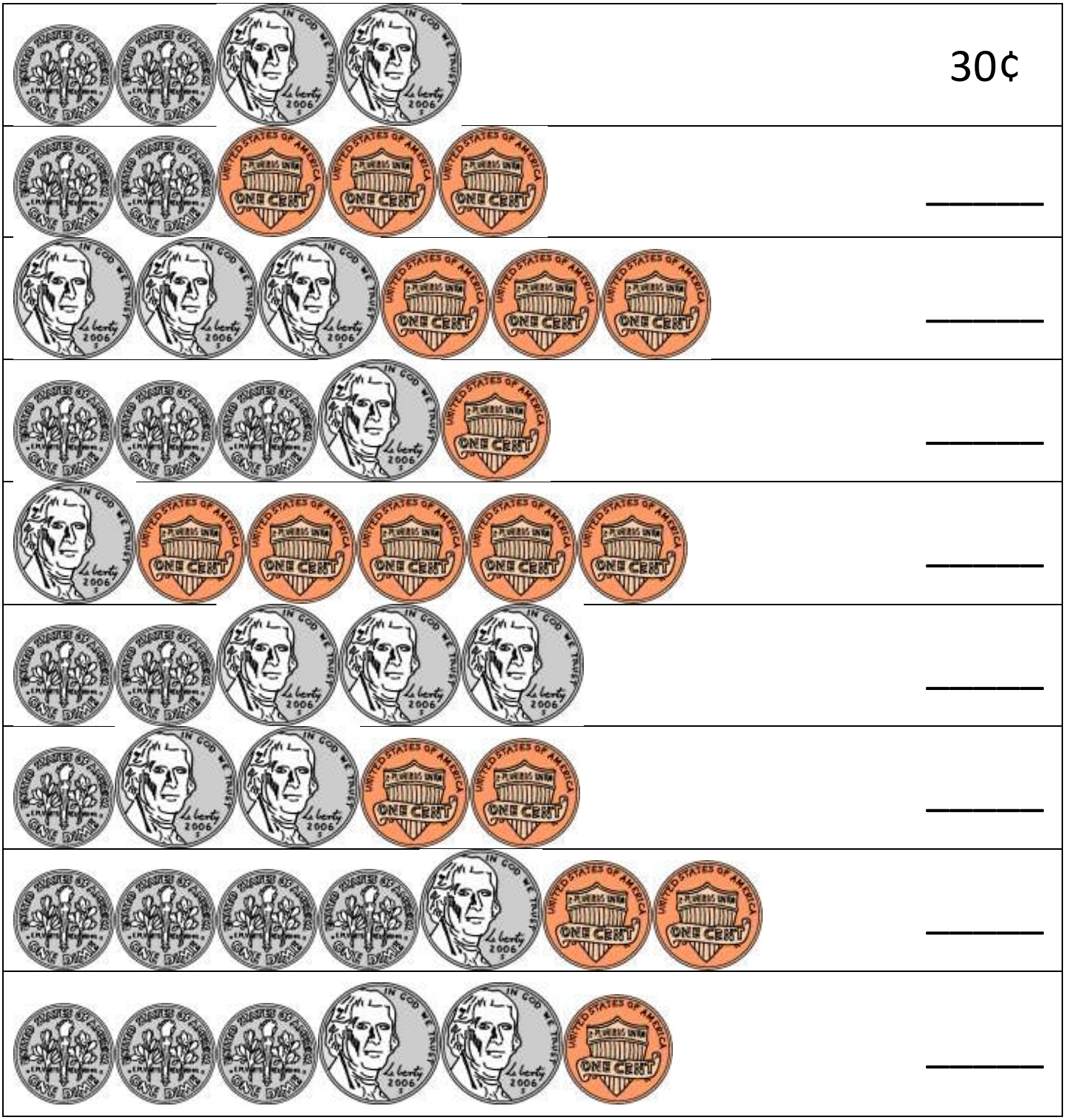

Write the total amount of money at the end of each row.

Name Date

COUNT THE COINS TO $1 SHEET 2 ANSWERS

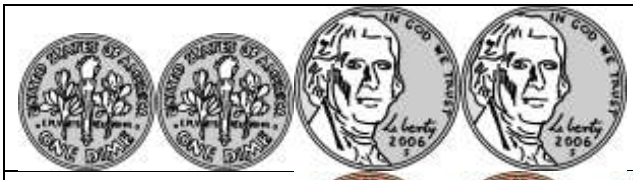	30¢
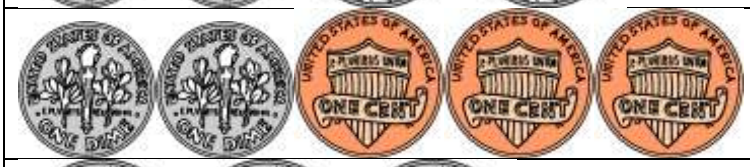	23¢
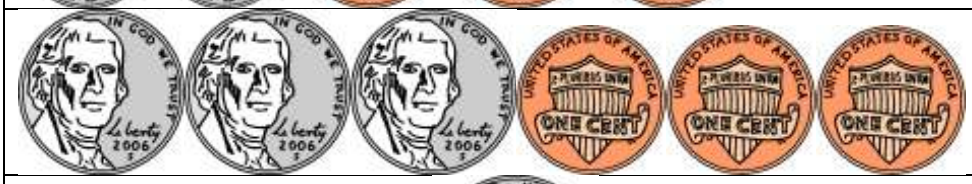	18¢
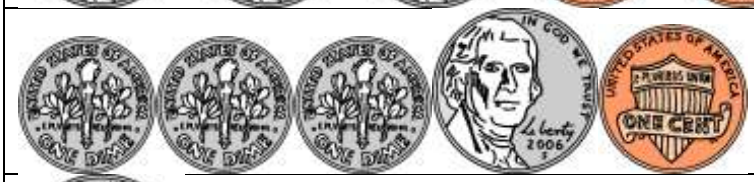	36¢
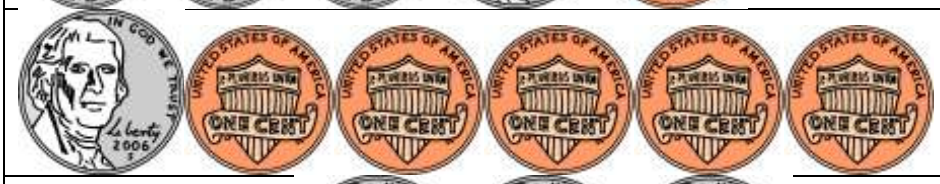	10¢
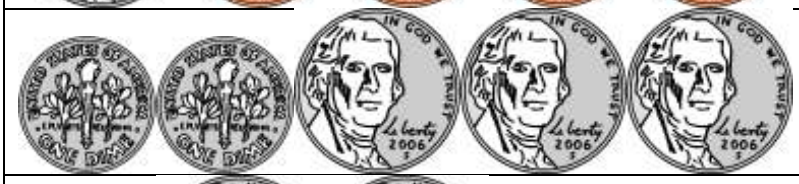	35¢
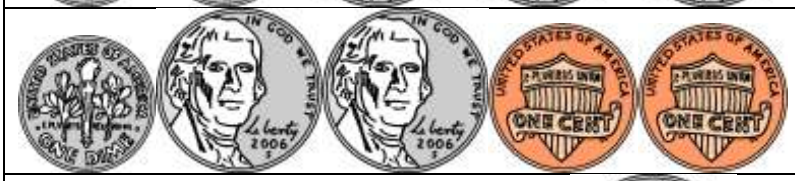	22¢
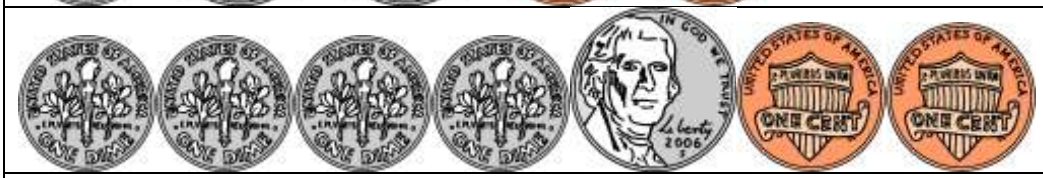	47¢
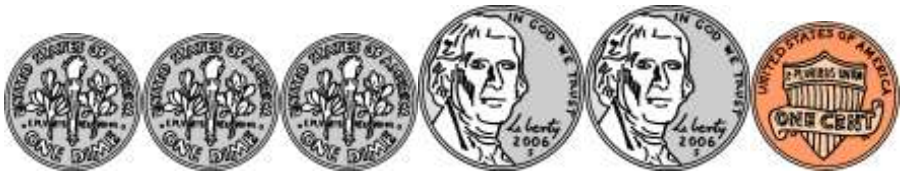	41¢