Name Date

COUNT THE COINS TO $1 SHEET 1

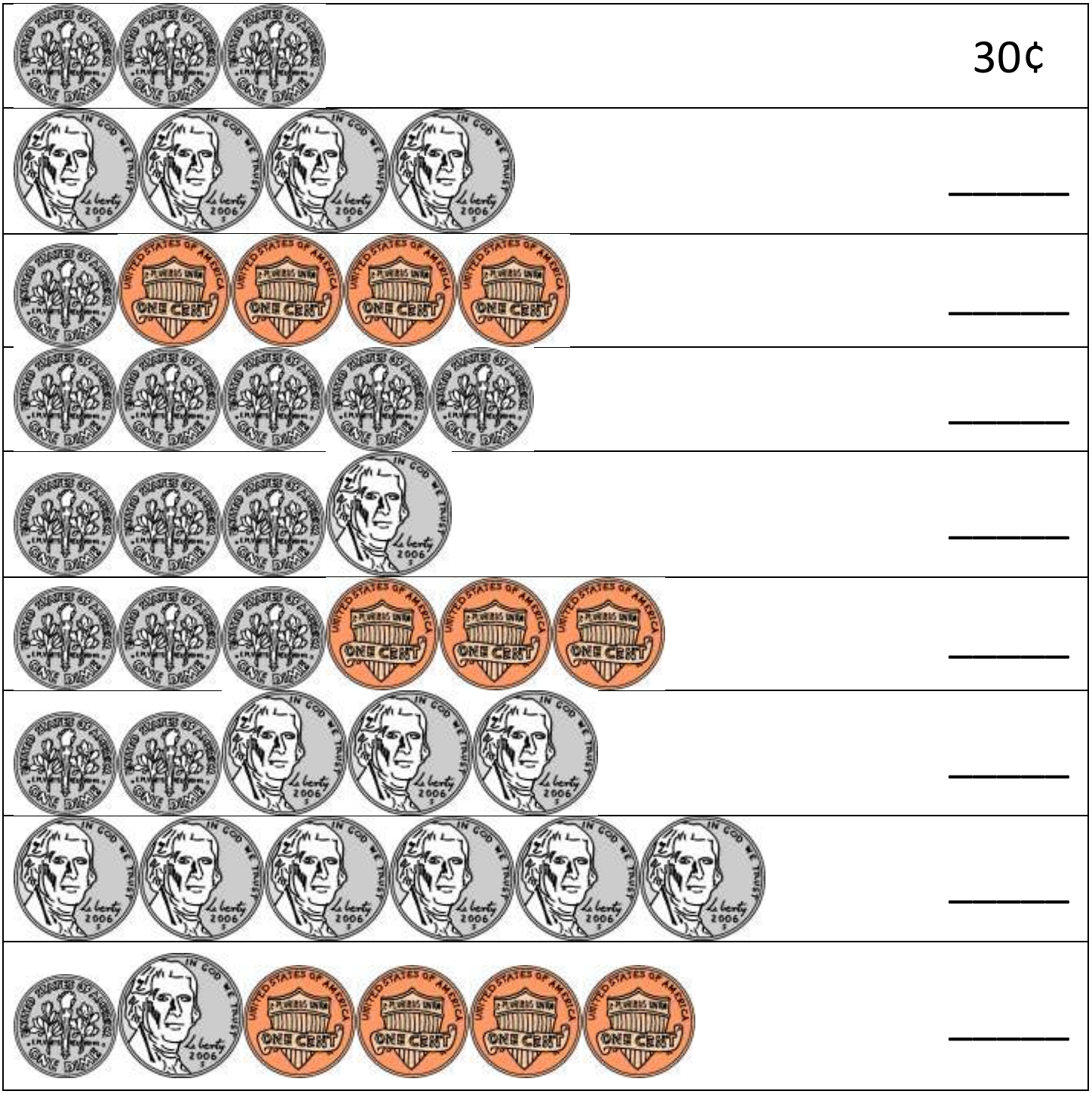

Write the total amount of money at the end of each row.

Name Date

COUNT THE COINS TO $1 SHEET 1 ANSWERS

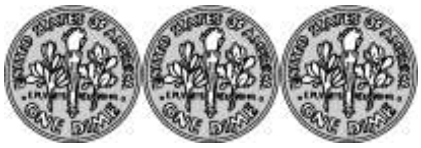	30¢
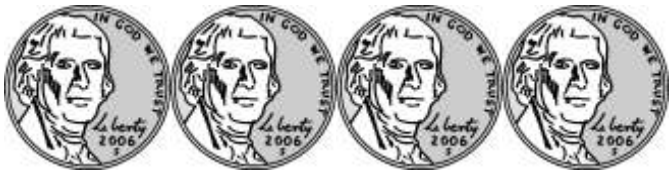	20¢
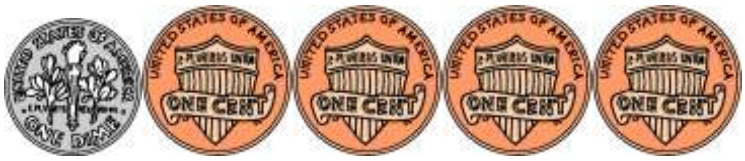	14¢
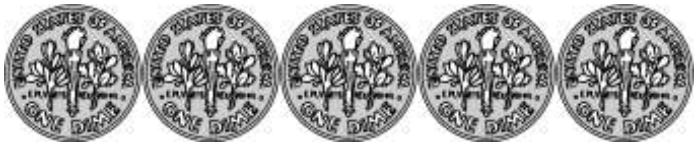	50¢
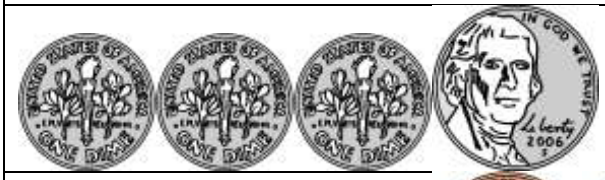	35¢
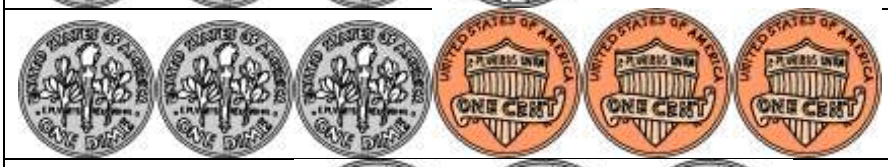	33¢
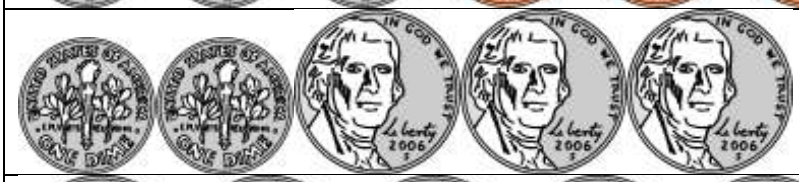	35¢
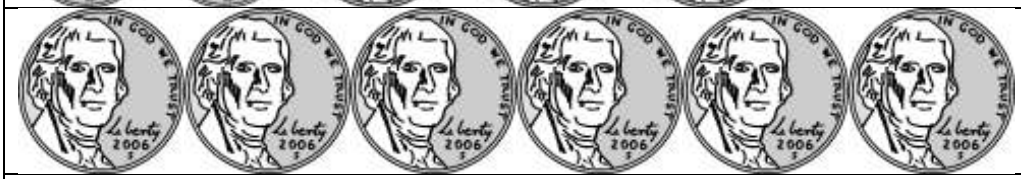	30¢
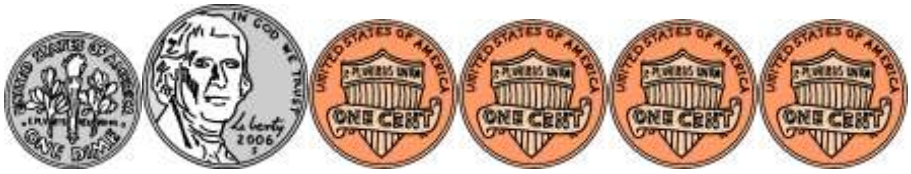	19¢