Name Date

MATCH THE SHAPE SHEET 1

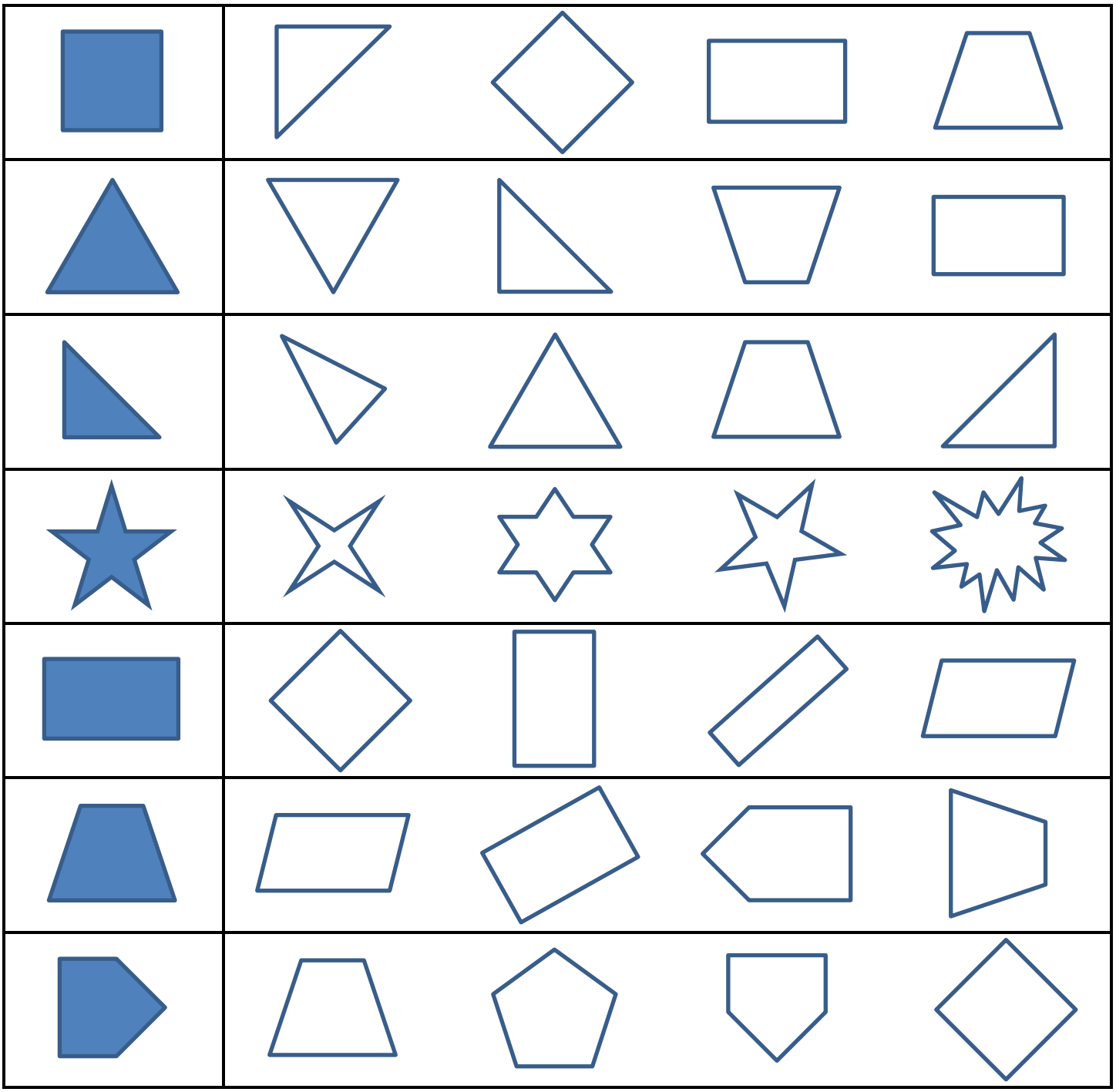

Shade the shape that is the same as the first shape in each row.

Watch out because the shape might have been flipped over or rotated!

Name Date

MATCH THE SHAPE SHEET 1 ANSWERS

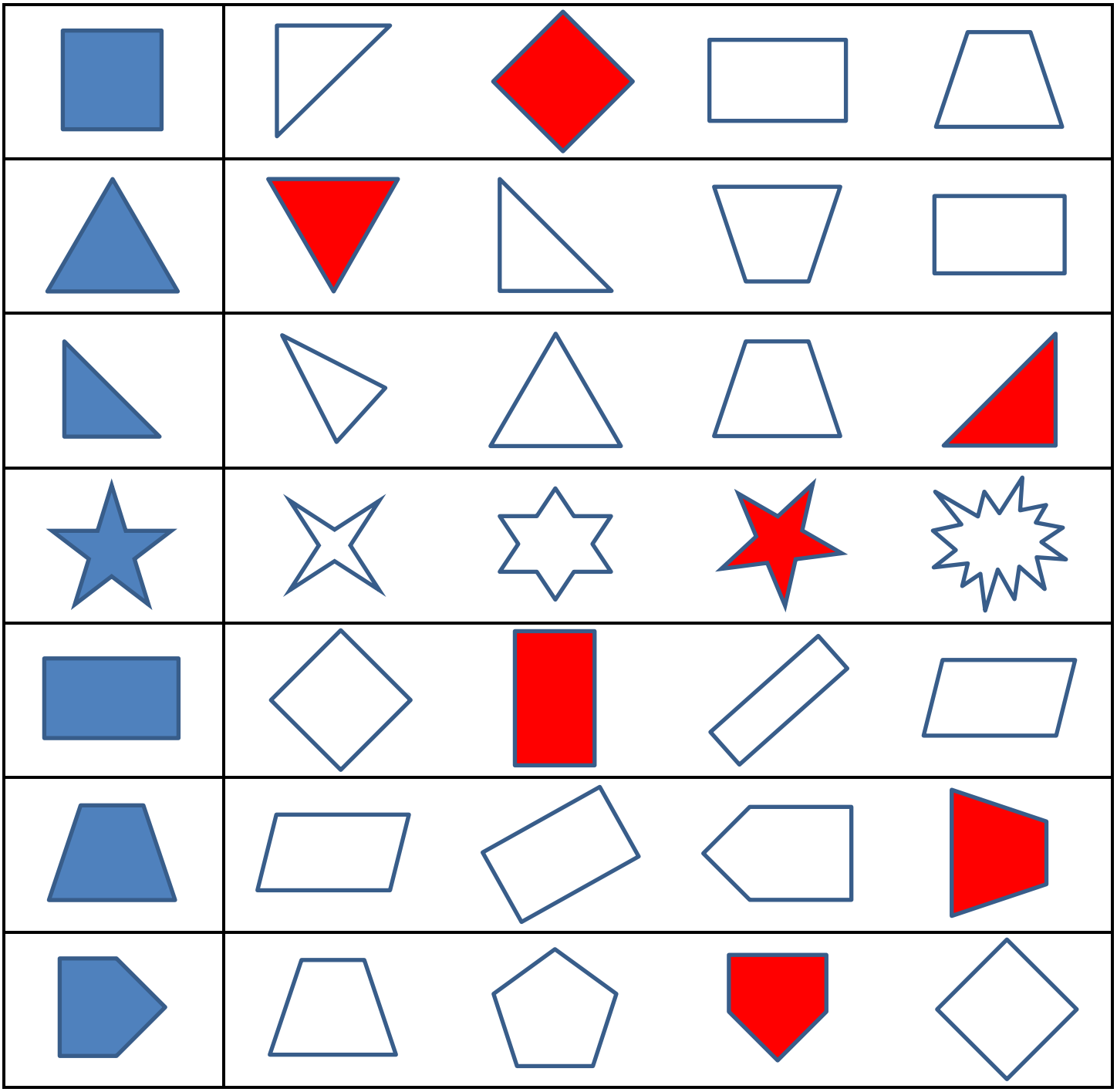