Name Date

NAME THE 3D SHAPES 1

Write the correct name for each shape using the list below.

1)	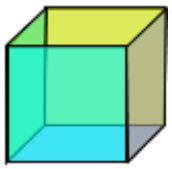	cuboid	7)	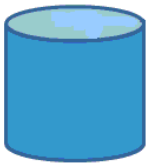	
2)	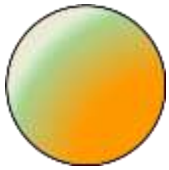		8)	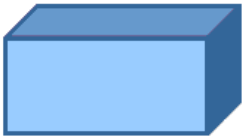	
3)	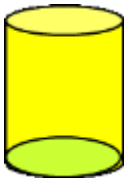		9)	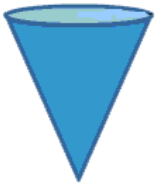	
4)	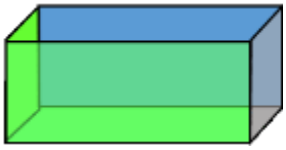		10)	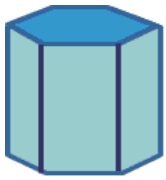	
5)	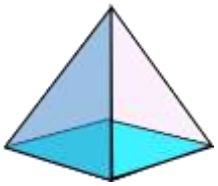		11)	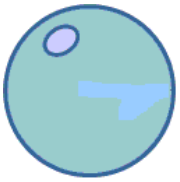	
6)	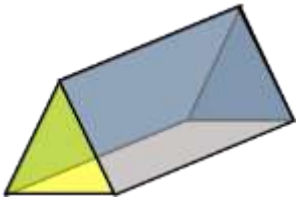		12)	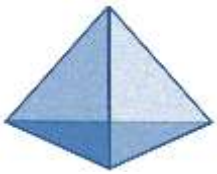	

cuboid	cuboid	prism
pyramid	cone	cylinder

Name Date

NAME THE 3D SHAPES 1 ANSWERS

Write the correct name for each shape using the list below.

1)	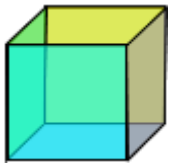	cuboid	7)	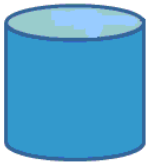	cylinder
2)	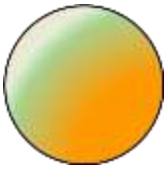	sphere	8)	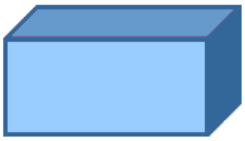	cuboid or prism
3)	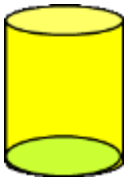	cylinder	9)	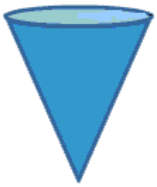	cone
4)	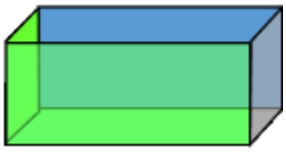	cuboid or prism	10)	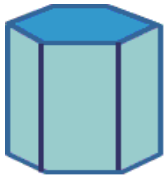	prism
5)	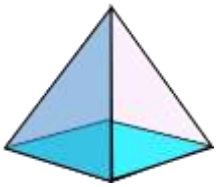	pyramid	11)	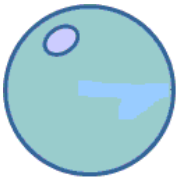	sphere
6)	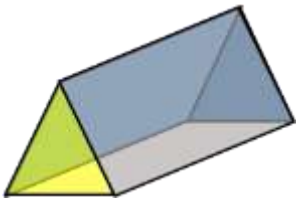	prism	12)	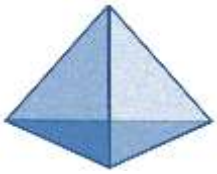	pyramid

cuboid	cuboid	prism
pyramid	cone	cylinder