Name Date

IDENTIFY 3D SHAPES 2

Circle the correct word to describe each shape.

1)	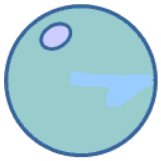	cone	sphere	cylinder	prism
2)	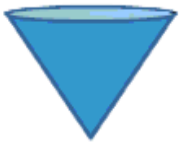	cube	sphere	cone	pyramid
3)	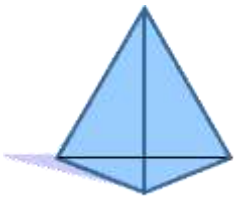	pyramid	cuboid	cylinder	prism
4)	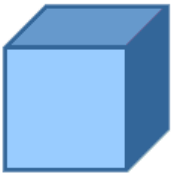	sphere	cone	pyramid	cube
5)	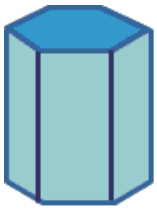	pyramid	cuboid	prism	cylinder
6)	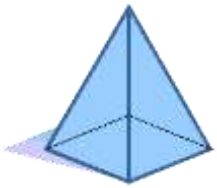	prism	cone	pyramid	sphere
7)	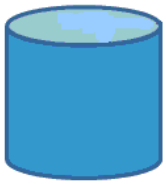	sphere	prism	cone	cylinder

Name Date

IDENTIFY 3D SHAPES 2 ANSWERS

Circle the correct word to describe each shape.

1)	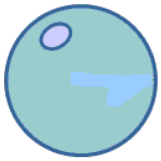	cone	sphere	cylinder	prism
2)	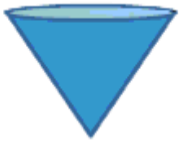	cube	sphere	cone	pyramid
3)	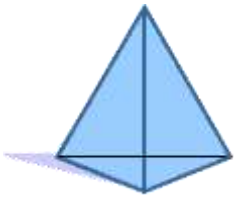	pyramid	cuboid	cylinder	prism
4)	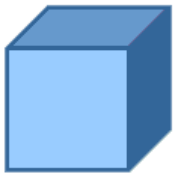	sphere	cone	pyramid	cube
5)	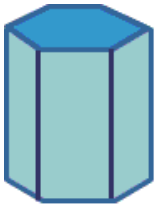	pyramid	cuboid	prism	cylinder
6)	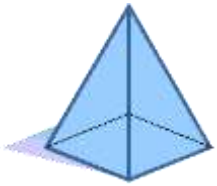	prism	cone	pyramid	sphere
7)	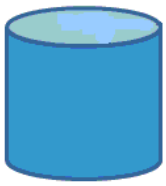	sphere	prism	cone	cylinder