Name Date

IDENTIFY 3D SHAPES 1

Circle the correct word to describe each shape.

1)	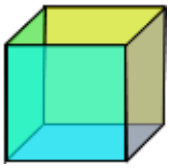	sphere	cube	pyramid	cylinder
2)	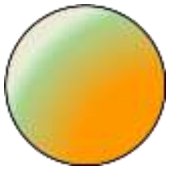	sphere	cube	cylinder	cone
3)	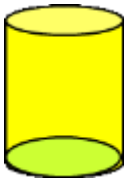	cuboid	cylinder	pyramid	prism
4)	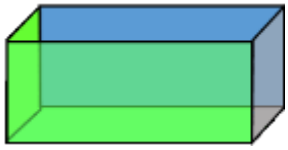	sphere	pyramid	cuboid	cylinder
5)	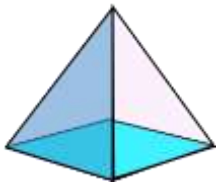	pyramid	prism	sphere	cone
6)	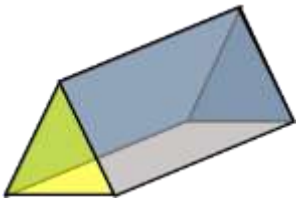	sphere	cuboid	cylinder	prism
7)	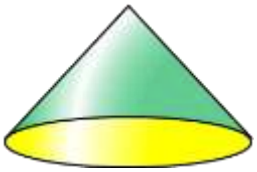	cube	sphere	cylinder	cone

Name Date

IDENTIFY 3D SHAPES 1 ANSWERS

Circle the correct word to describe each shape.

1)	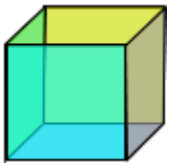	sphere	cube	pyramid	cylinder
2)	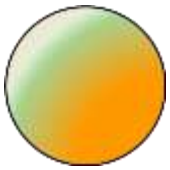	sphere	cube	cylinder	cone
3)	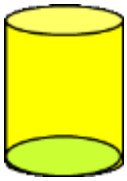	cuboid	cylinder	pyramid	prism
4)	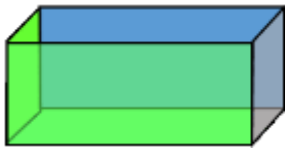	sphere	pyramid	cuboid	cylinder
5)	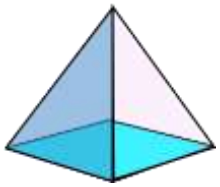	pyramid	prism	sphere	cone
6)	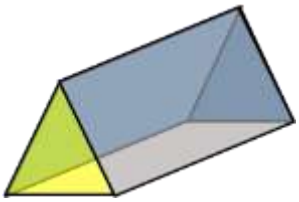	sphere	cuboid	cylinder	prism
7)	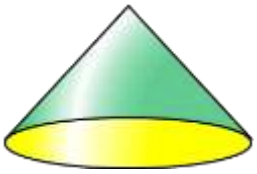	cube	sphere	cylinder	cone