Name Date

FACES, EDGES AND VERTICES SHEET 1

Complete the number of faces, edges and vertices in this table.

	Shape	faces	edges	vertices
1)	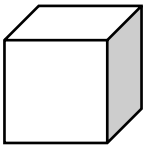	6	12	8
2)	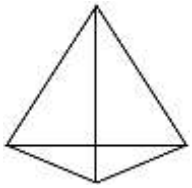	4		
3)	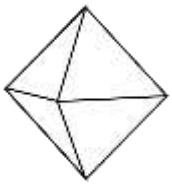			6
4)	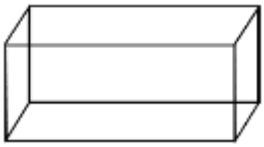		12	
5)	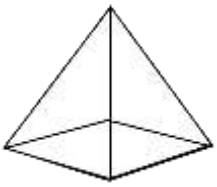	5		
6)	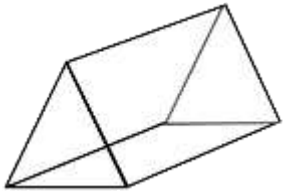		9	
7)	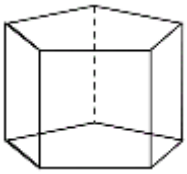			10

Name Date

FACES, EDGES AND VERTICES SHEET 1 ANSWERS

Count the number of faces, edges and vertices.

	Shape	faces	edges	vertices
1)	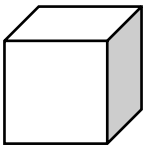	6	12	8
2)	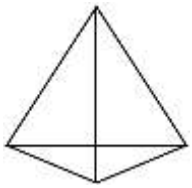	4	6	4
3)	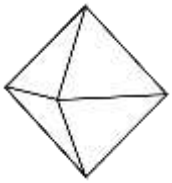	8	12	6
4)	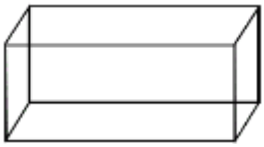	6	12	8
5)	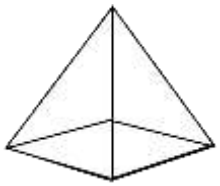	5	8	5
6)	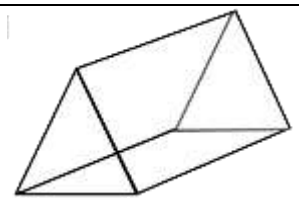	5	9	6
7)	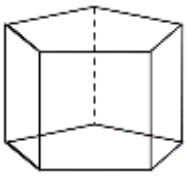	7	15	10