Name Date

IDENTIFY THE TRIANGLES 4

Shade the triangles as follows:

Acute triangles	all acute angles	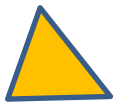	Orange
Obtuse triangles	one obtuse angle	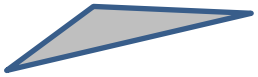	Grey
Right triangles	one right angle	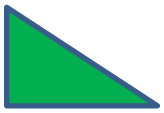	Green

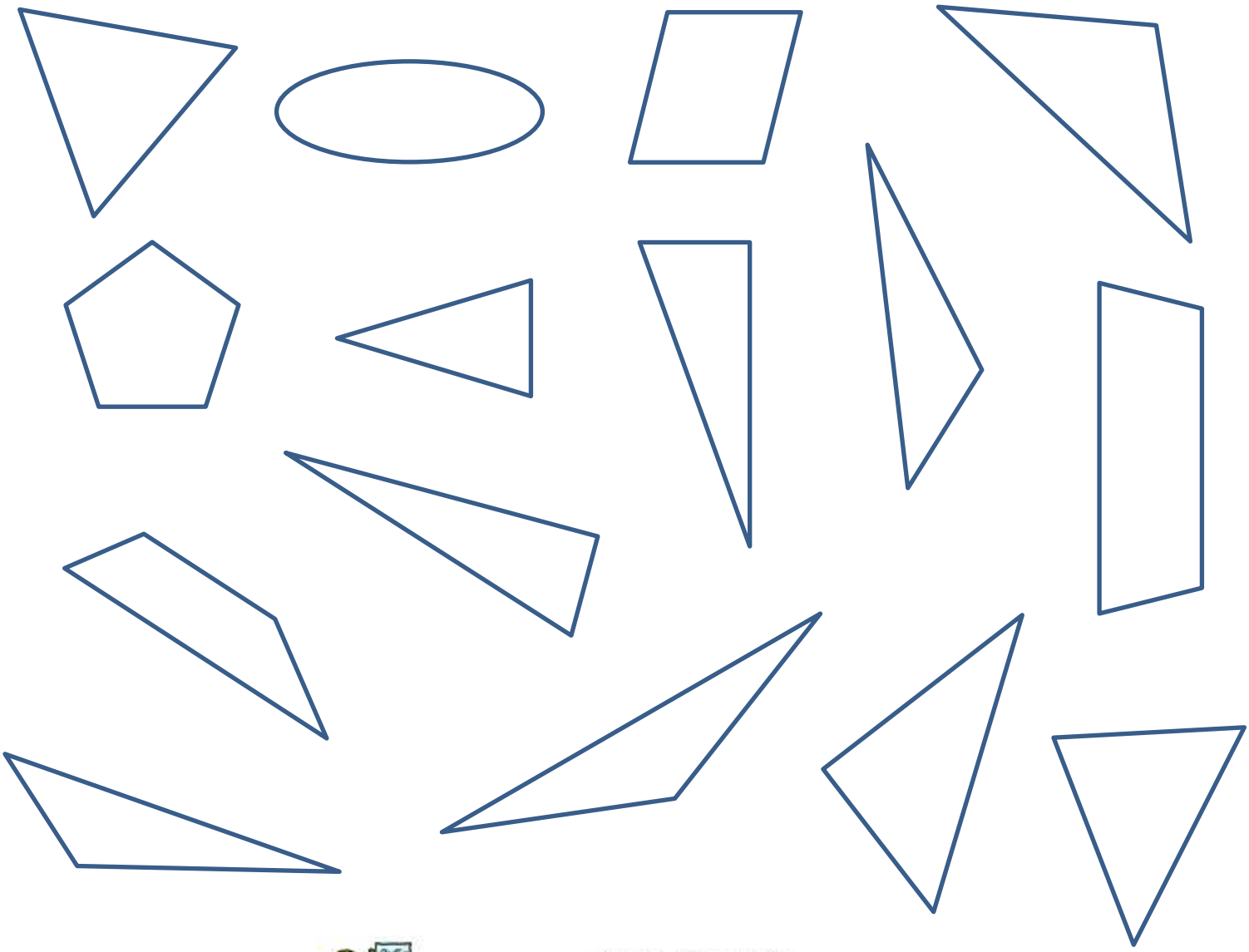

Name Date

IDENTIFY THE TRIANGLES 4 ANSWERS

Shade the triangles as follows:

Acute triangles	all acute angles	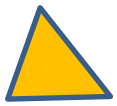	Orange
Obtuse triangles	one obtuse angle	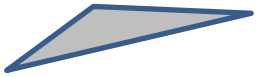	Grey
Right triangles	one right angle	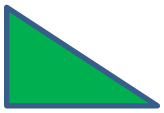	Green

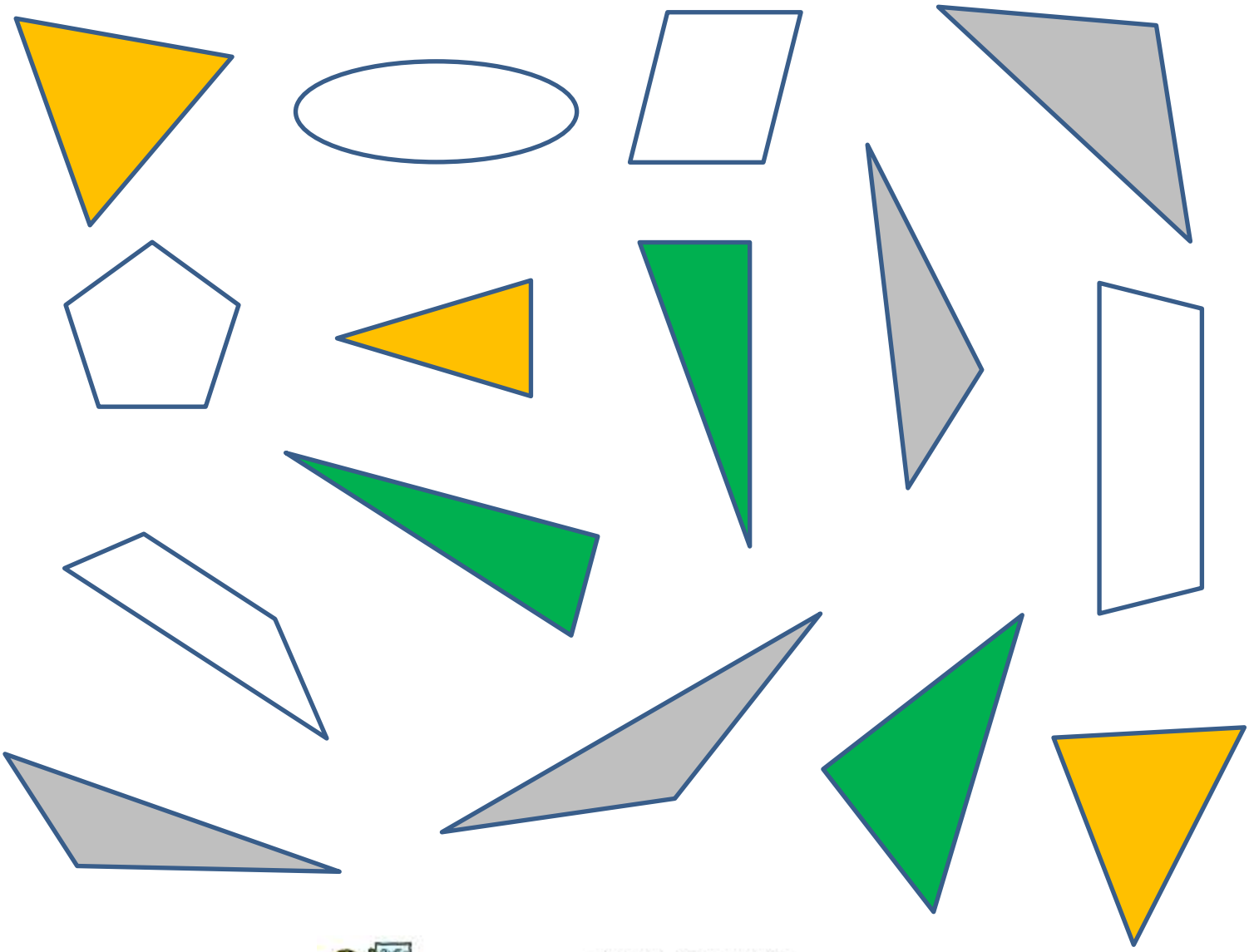