Name Date

IDENTIFY THE TRIANGLES 3

Shade the triangles as follows:

Acute triangles	all acute angles	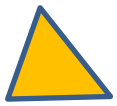	Orange
Obtuse triangles	one obtuse angle	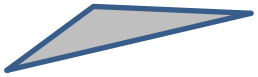	Grey
Right triangles	one right angle	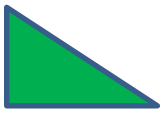	Green

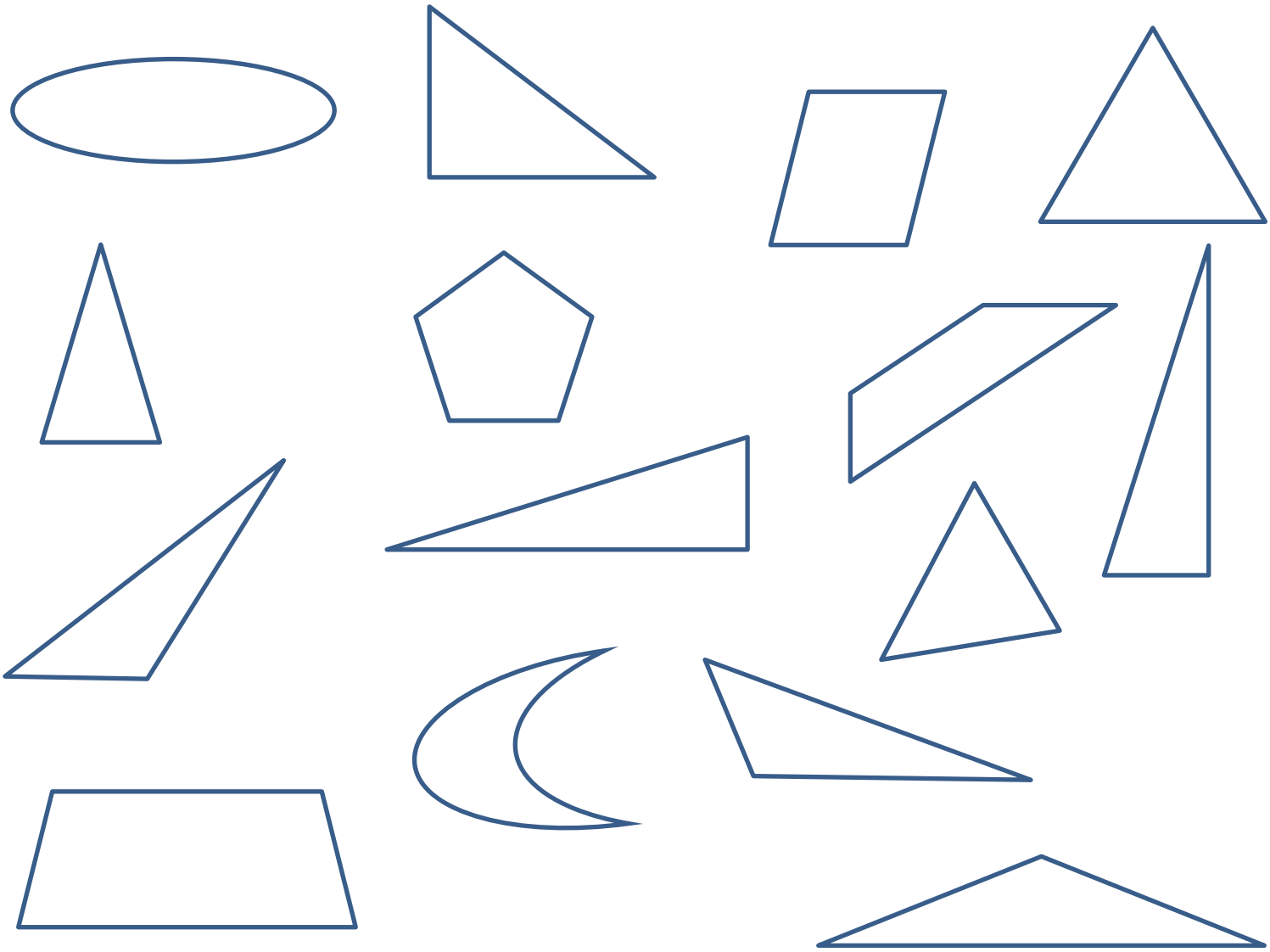

Name Date

IDENTIFY THE TRIANGLES 3 ANSWERS

Shade the triangles as follows:

Acute triangles	all acute angles	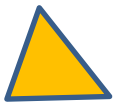	Red
Obtuse triangles	one obtuse angle	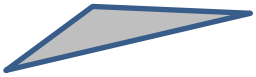	Blue
Right triangles	one right angle	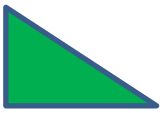	Green

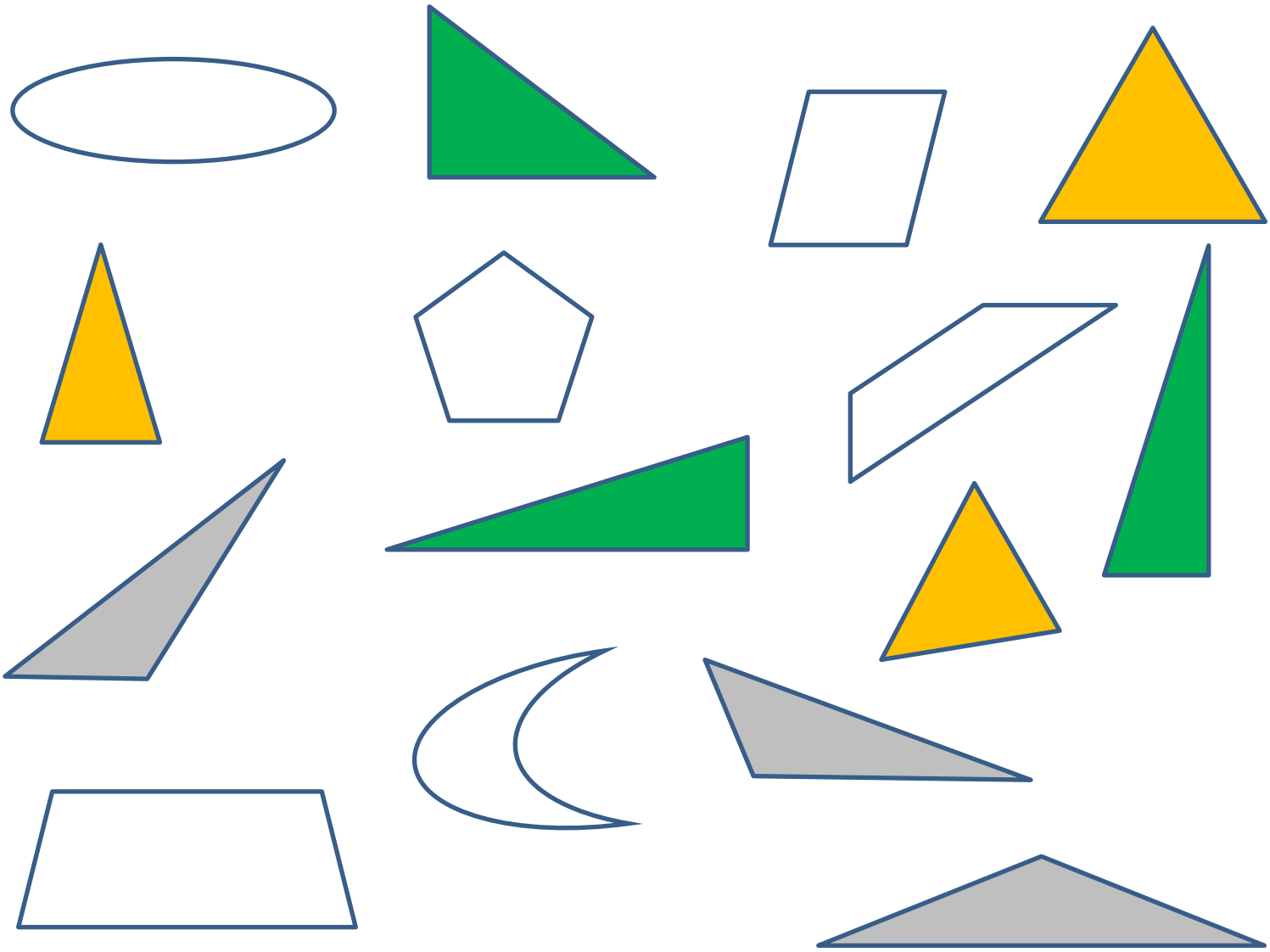