Name Date

IDENTIFY THE TRIANGLES 2

Shade the triangles as follows:

Equilateral triangles	all sides equal all angles equal	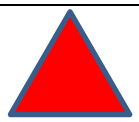	Red
Isosceles triangles	2 sides equal 2 angles equal	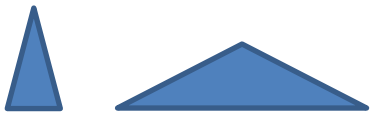	Blue
Scalene triangles	no sides equal no angles equal	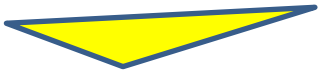	Yellow

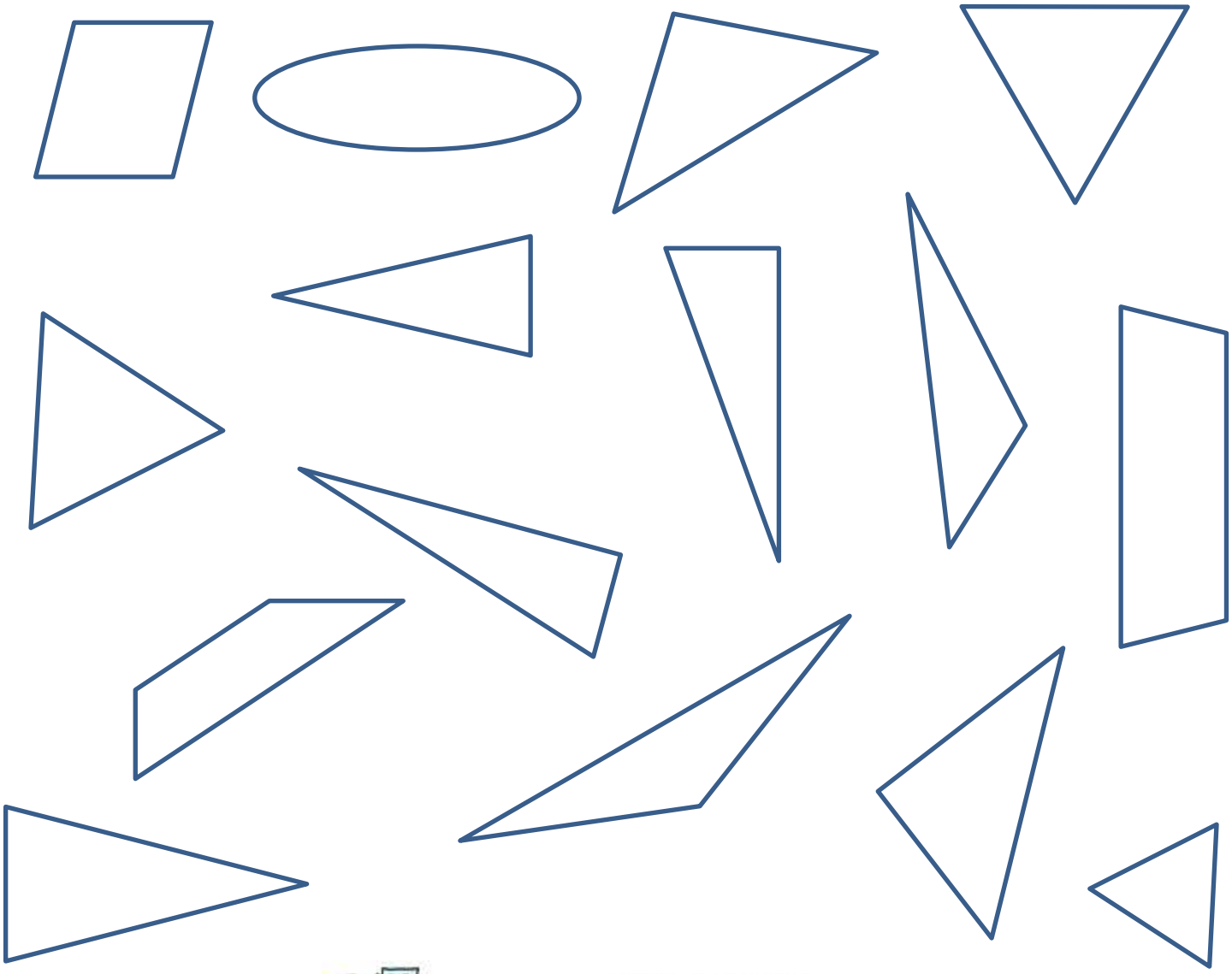

Name Date

IDENTIFY THE TRIANGLES 2 ANSWERS

Shade the triangles as follows:

Equilateral triangles	all sides equal all angles equal	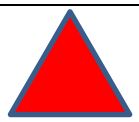	Red
Isosceles triangles	2 sides equal 2 angles equal	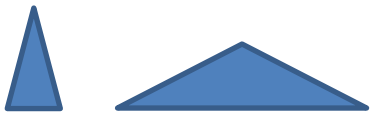	Blue
Scalene triangles	no sides equal no angles equal	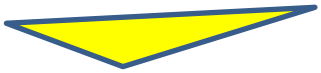	Yellow

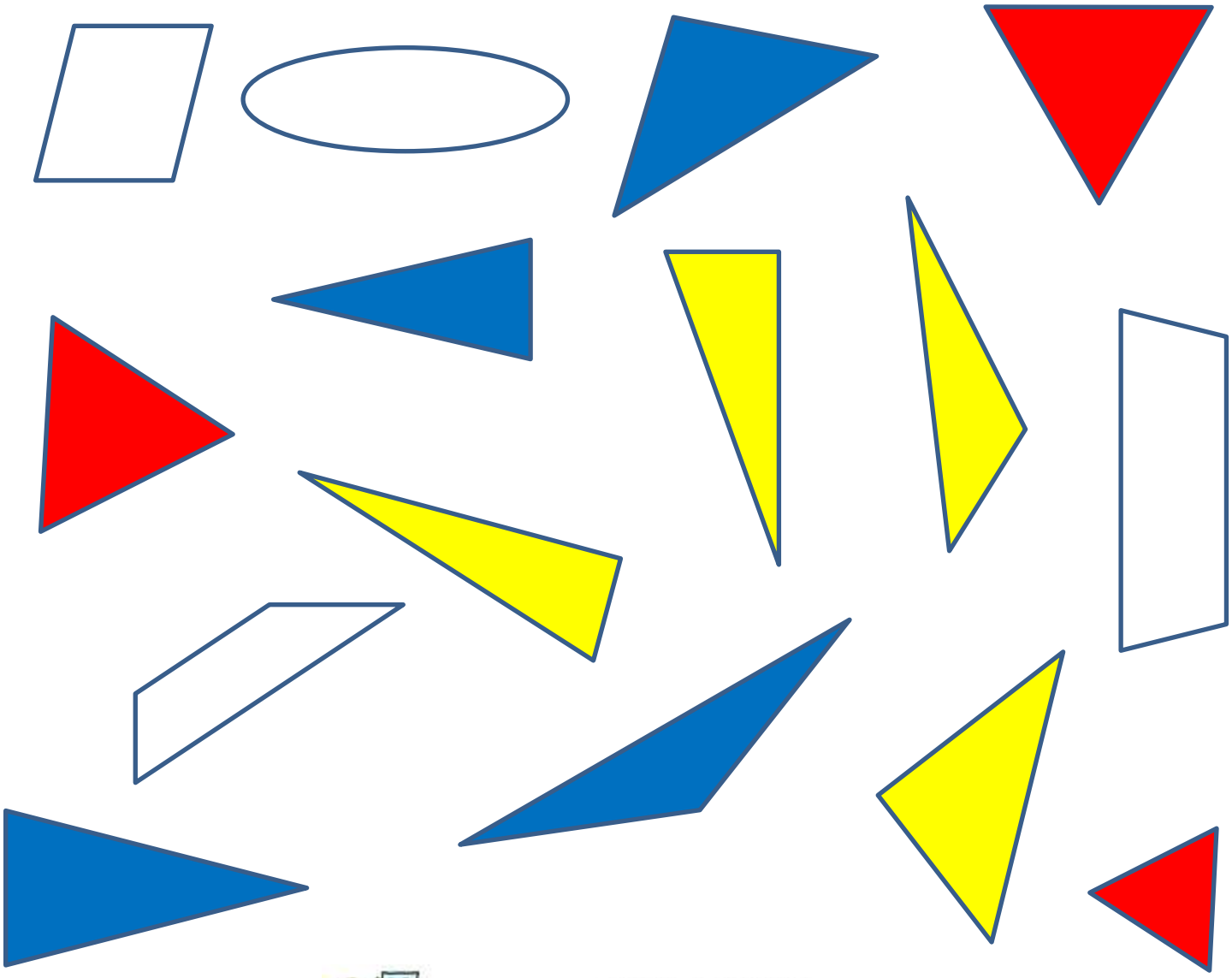