Name Date

DIVISION PROBLEMS 2.5

Use the pictures to help you to work out the division problems.

1)

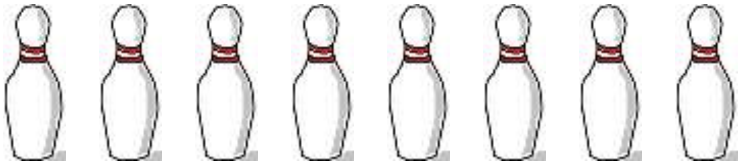

8 ÷ 2 = ____

2)

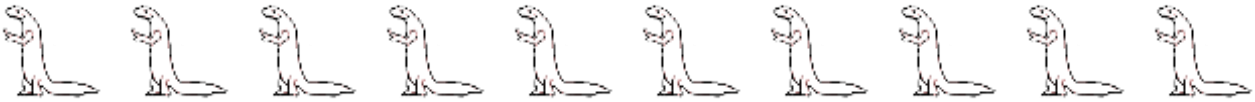

10 ÷ 5 = ____

3)

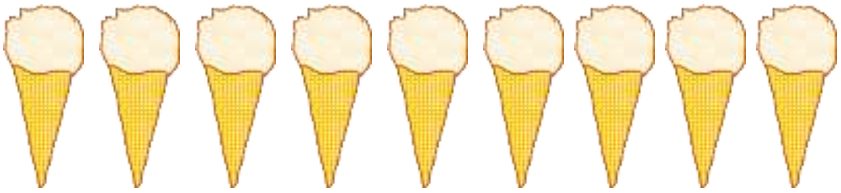

9 ÷ 3 = ____

4)

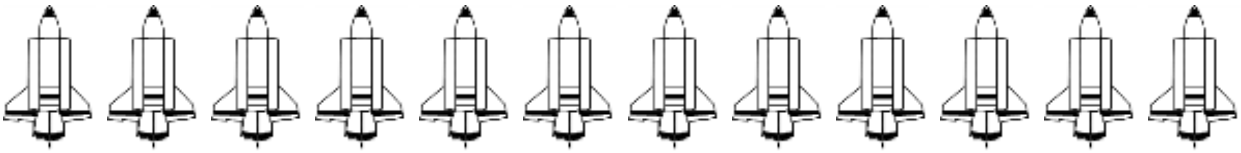

12 ÷ 6 = ____

5)

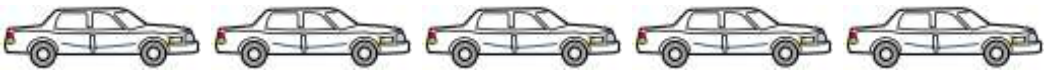

5 ÷ 5 = ____

6)

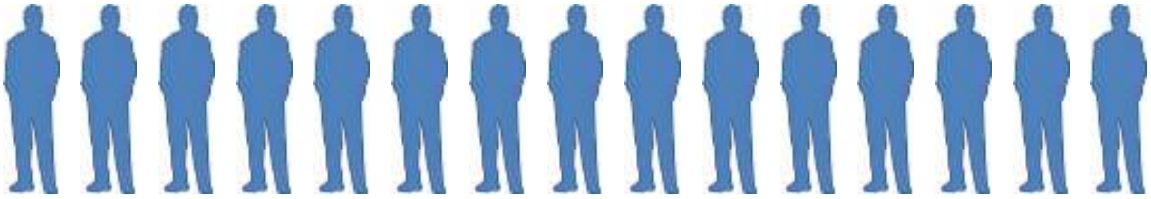

15 ÷ 3 = ____

Name Date

DIVISION PROBLEMS 2.5 ANSWERS

Use the pictures to help you to work out the division problems.

1)

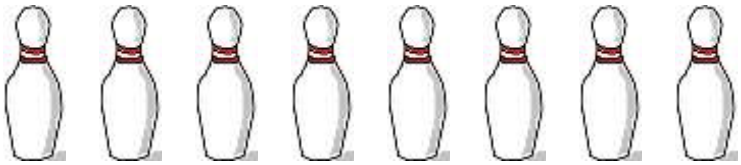

8 ÷ 2 = 4

2)

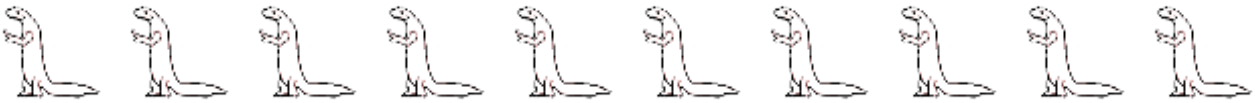

10 ÷ 5 = 2

3)

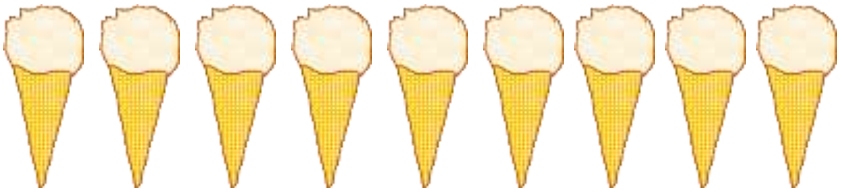

9 ÷ 3 = 3

4)

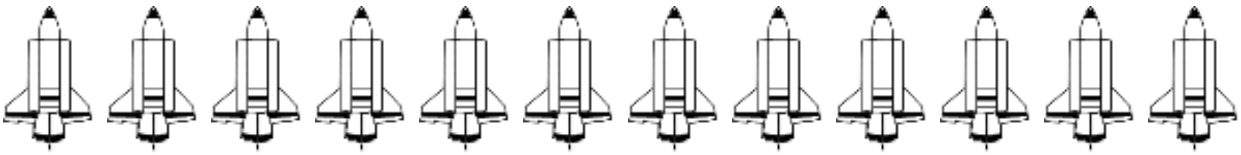

12 ÷ 6 = 2

5)

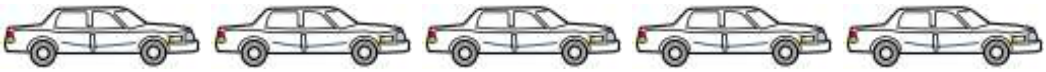

5 ÷ 5 = 1

6)

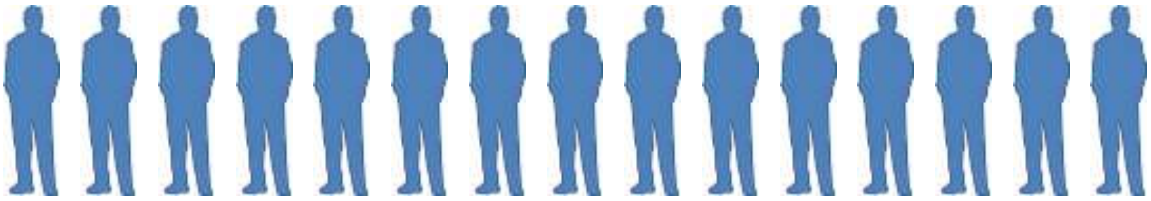

15 ÷ 3 = 5